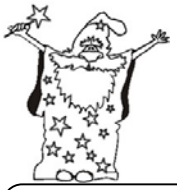

Name:

Be a Clock Wizard: Worksheet 7

Print the time for each clock:

1.

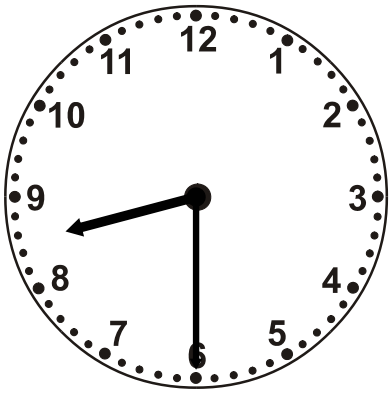

2.

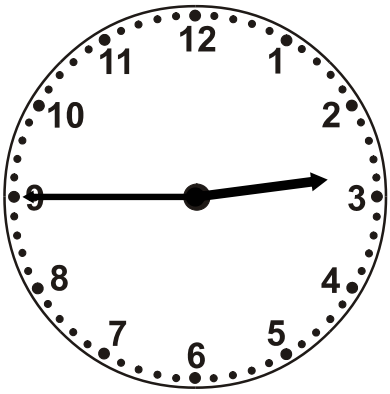

3.

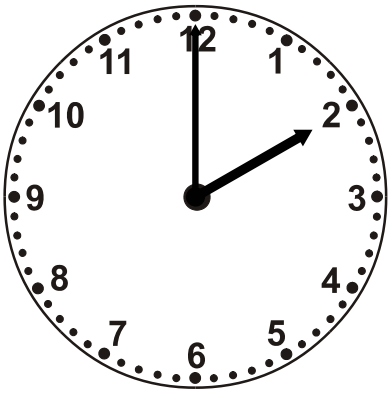

4.

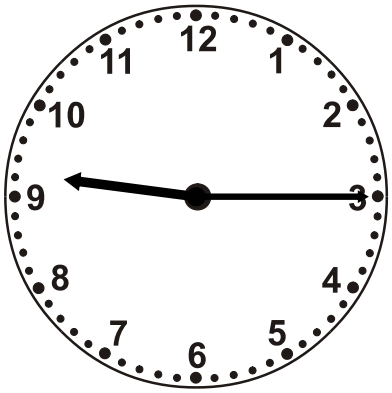

5.

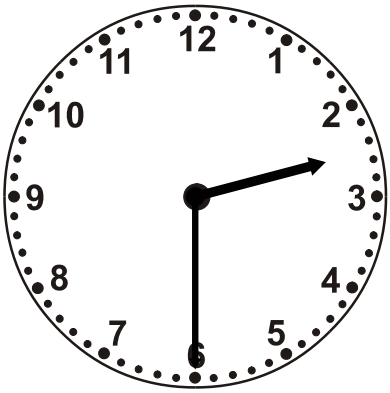

6.

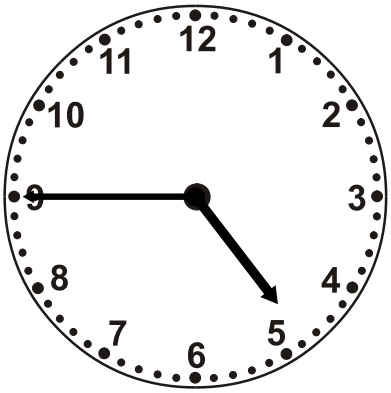

7.

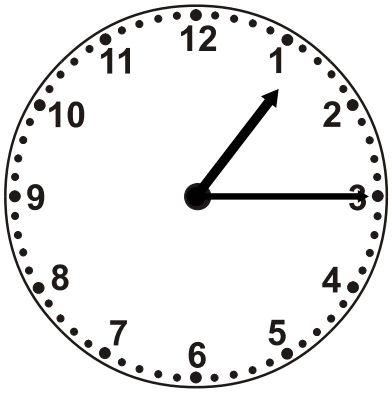

8.

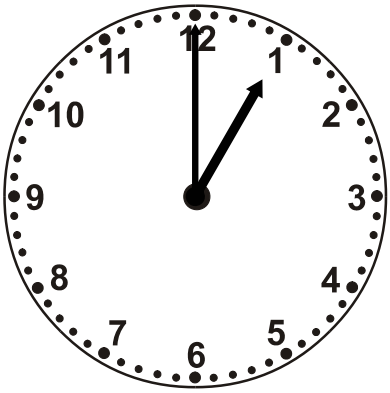

9.

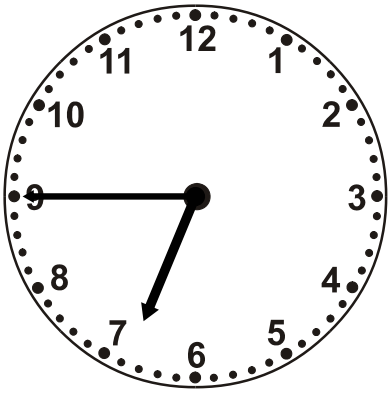