Name

Time to the Quarter Hour: Digital and Analog

Show the time for each clock.

1.
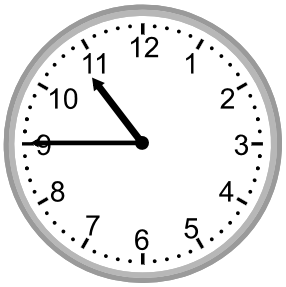

2.
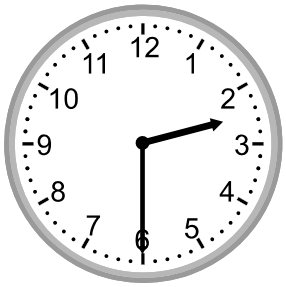

3.
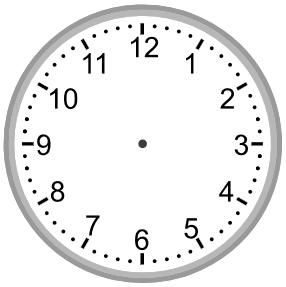

1:45

4.
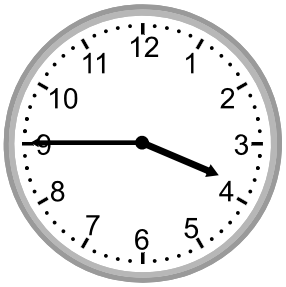

5.
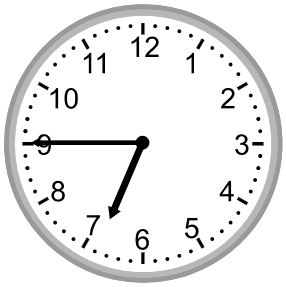

6.
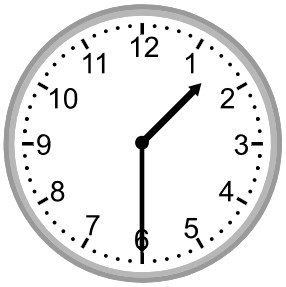

7.
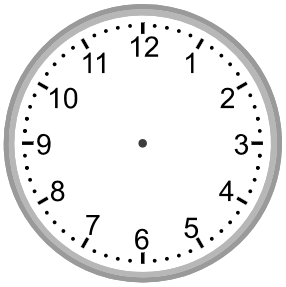

8:30

8.
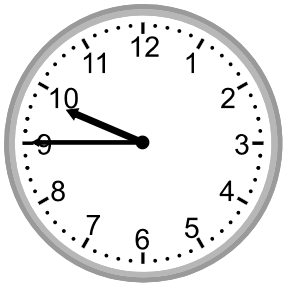

9.
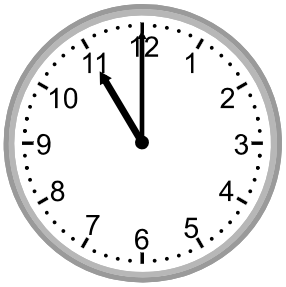

10.
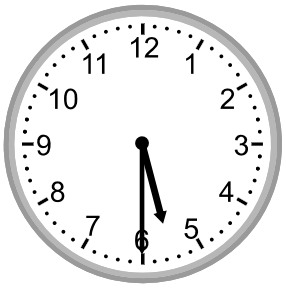

11.
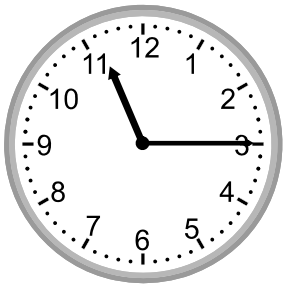

12.
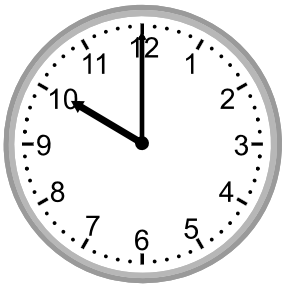

Name

Time to the Quarter Hour: Digital and Analog

Show the time for each clock.

1. 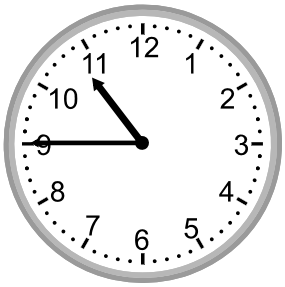

10:45

2. 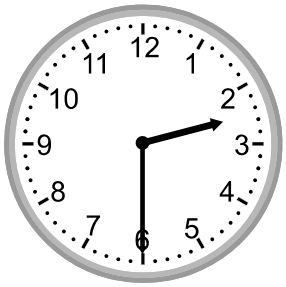

2:30

3. 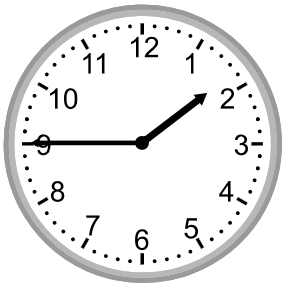

1:45

4. 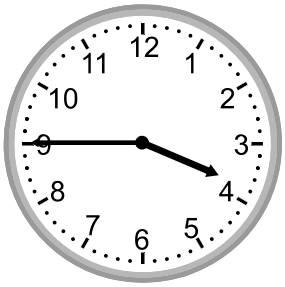

3:45

5. 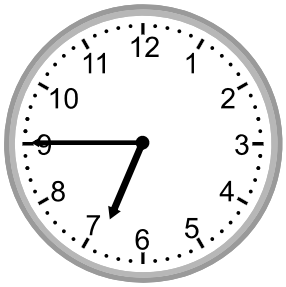

6:45

6. 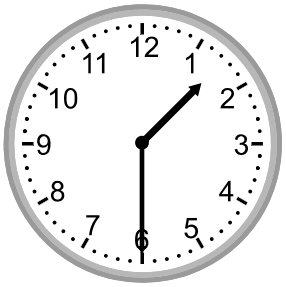

1:30

7. 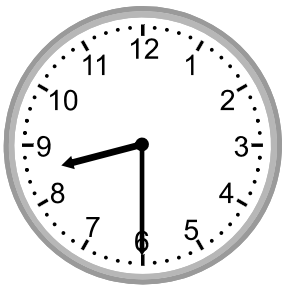

8:30

8. 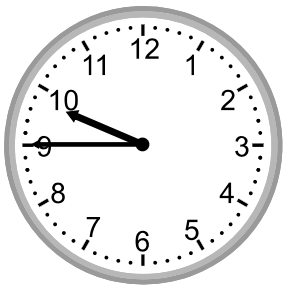

9:45

9. 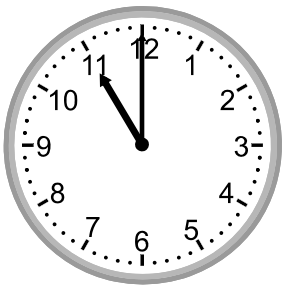

11:00

10. 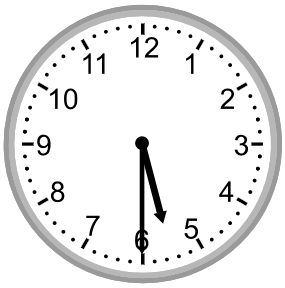

5:30

11. 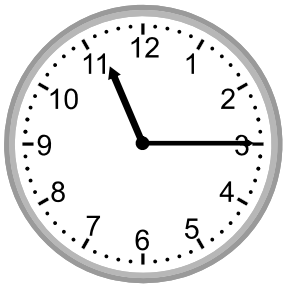

11:15

12. 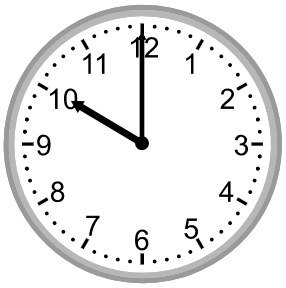

10:00