Name

Time to the Quarter Hour: Digital and Analog

Show the time for each clock.

1. 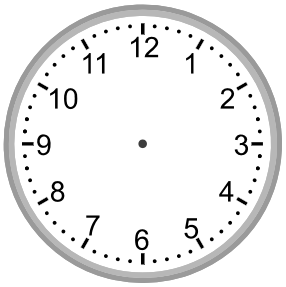

9:15

2. 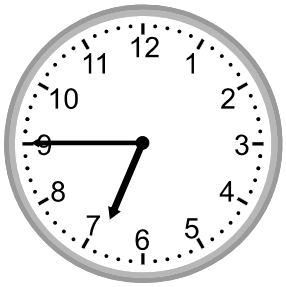

3. 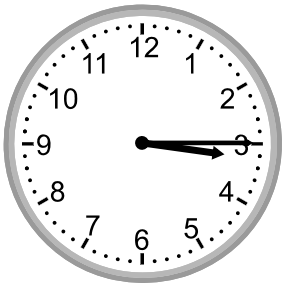

4. 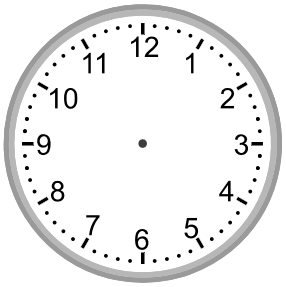

5:30

5. 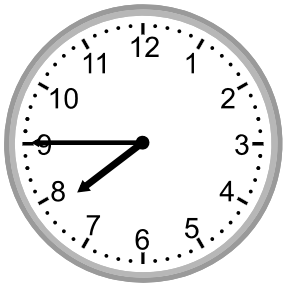

6. 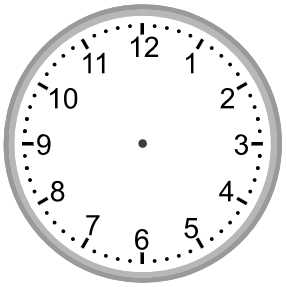

2:15

7. 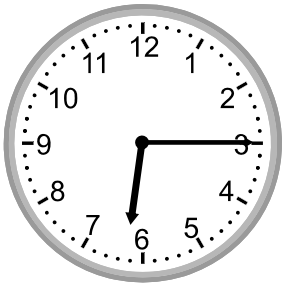

8. 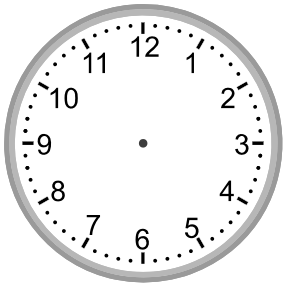

2:45

9. 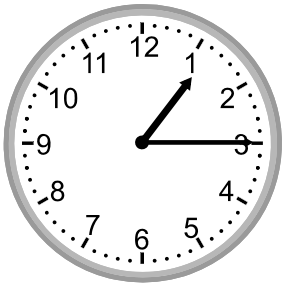

10. 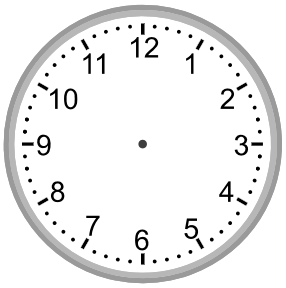

12:45

11. 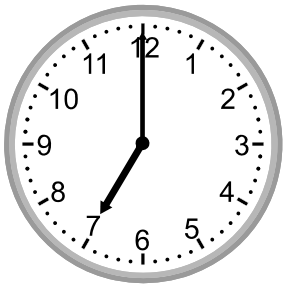

12. 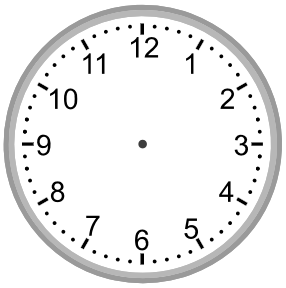

10:00

Name

Time to the Quarter Hour: Digital and Analog

Show the time for each clock.

1. 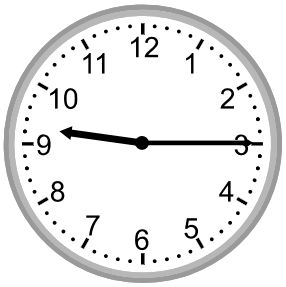

9:15

2. 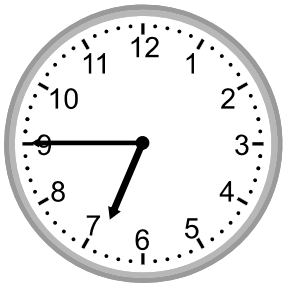

6:45

3. 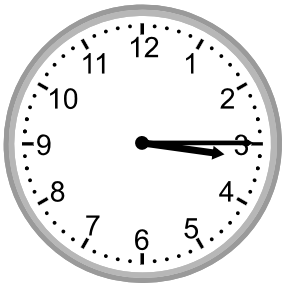

3:15

4. 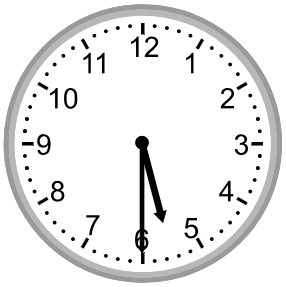

5:30

5. 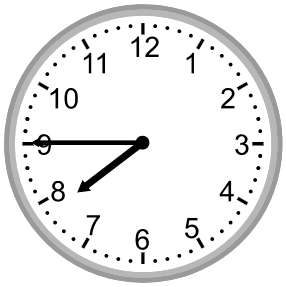

7:45

6. 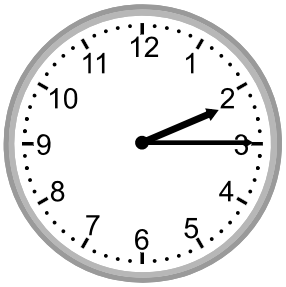

2:15

7. 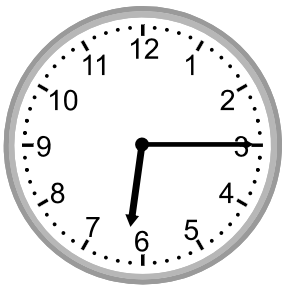

6:15

8. 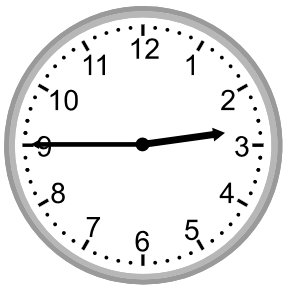

2:45

9. 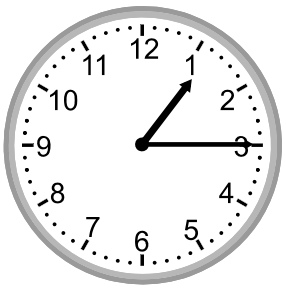

1:15

10. 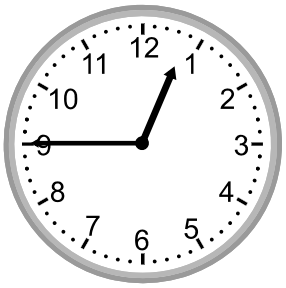

12:45

11. 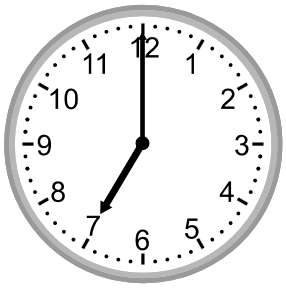

7:00

12. 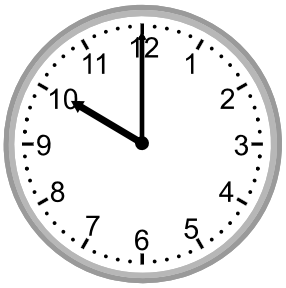

10:00