Name

Time to the Nearest Half Hour: Digital and Analog

Show the time for each clock.

1. 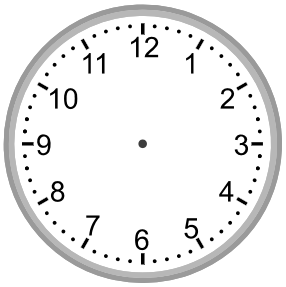

3:00

2. 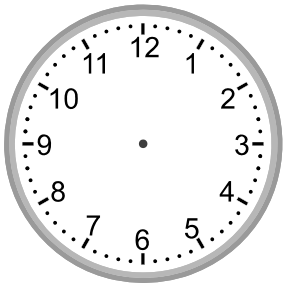

2:30

3. 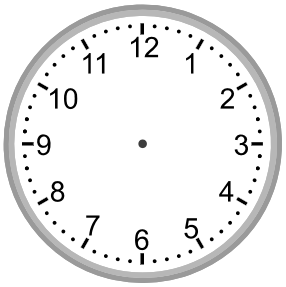

10:00

4. 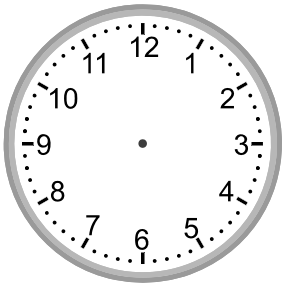

11:00

5. 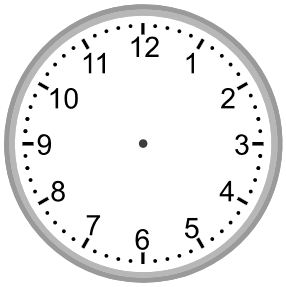

8:30

6. 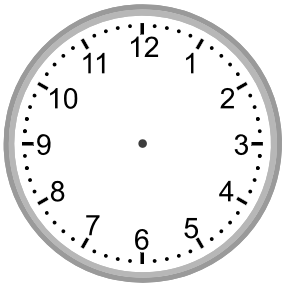

9:30

7. 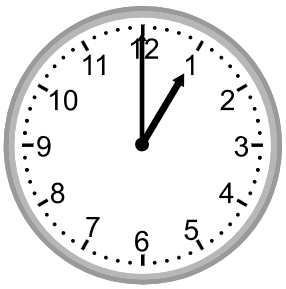

8. 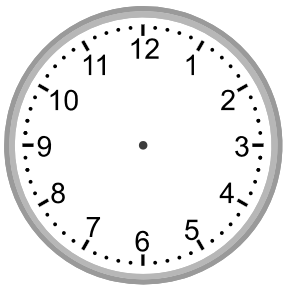

6:00

9. 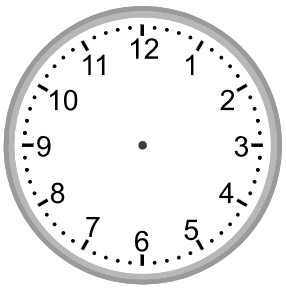

6:30

10. 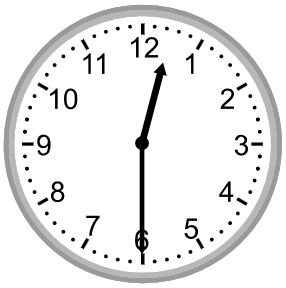

11. 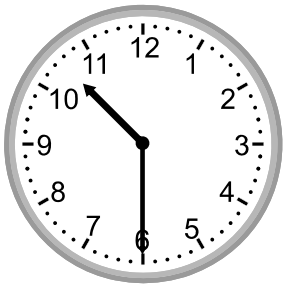

12. 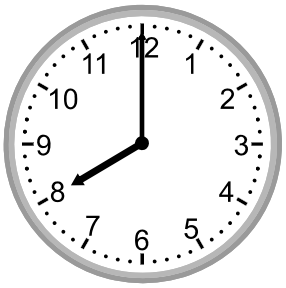

Name

Time to the Nearest Half Hour: Digital and Analog

Show the time for each clock.

1. 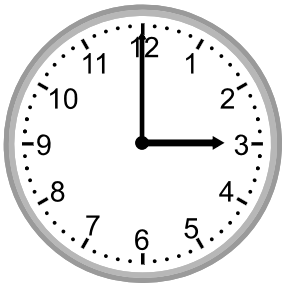

3:00

2. 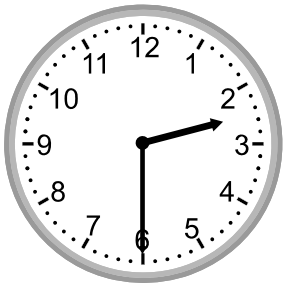

2:30

3. 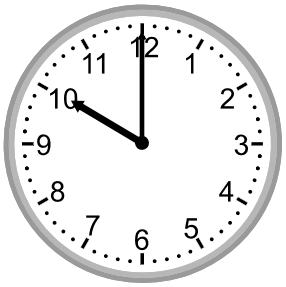

10:00

4. 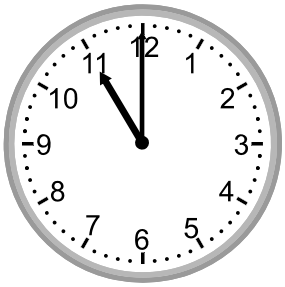

11:00

5. 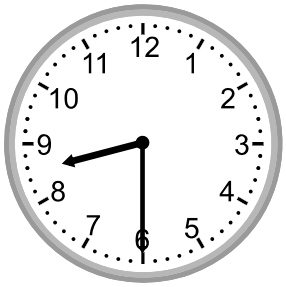

8:30

6. 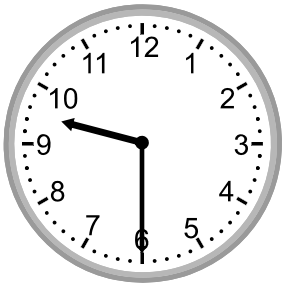

9:30

7. 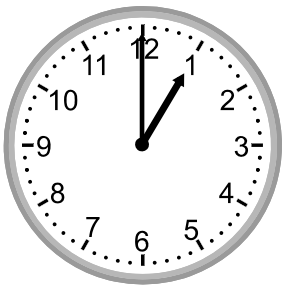

1:00

8. 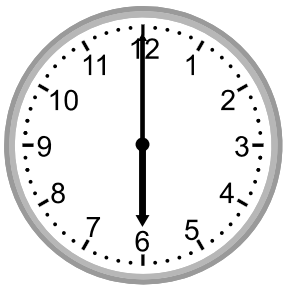

6:00

9. 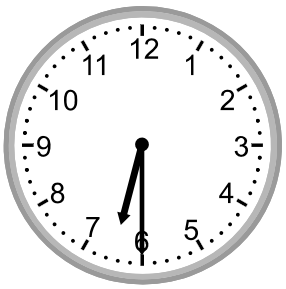

6:30

10. 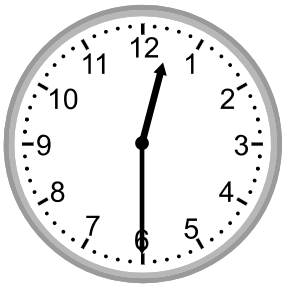

12:30

11. 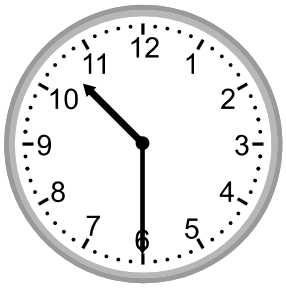

10:30

12. 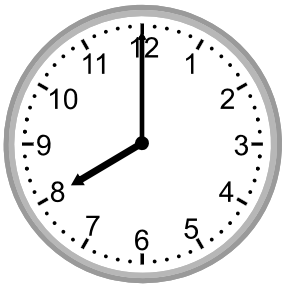

8:00