Name

Time to the Nearest Minute: Digital and Analog

Show the time for each clock.

1. 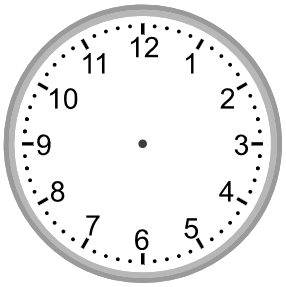

11:37

2. 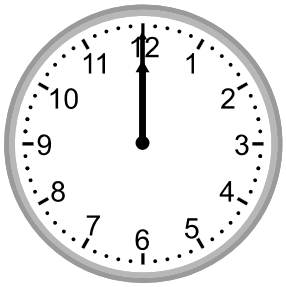

3. 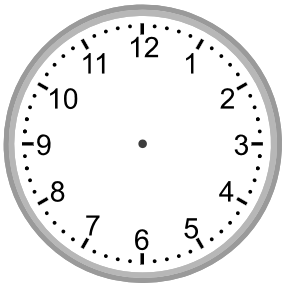

10:24

4. 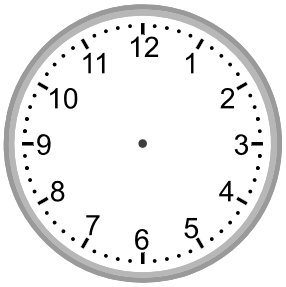

3:38

5. 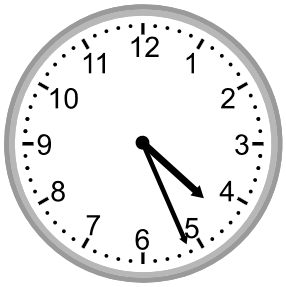

6. 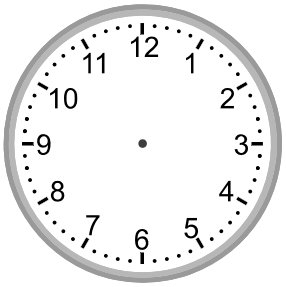

3:29

7. 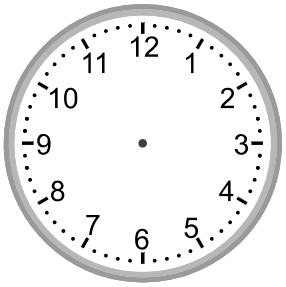

7:41

8. 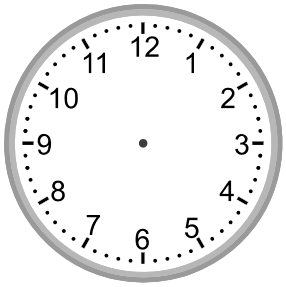

1:48

9. 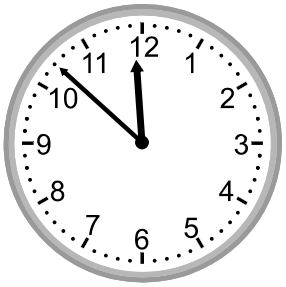

10. 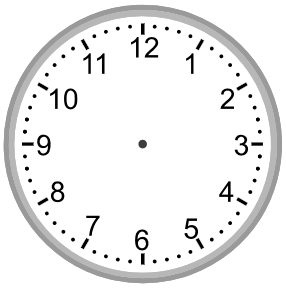

10:14

11. 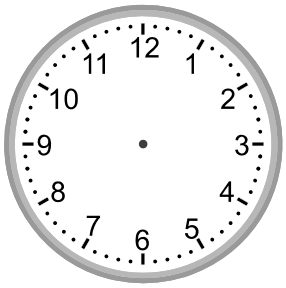

2:46

12. 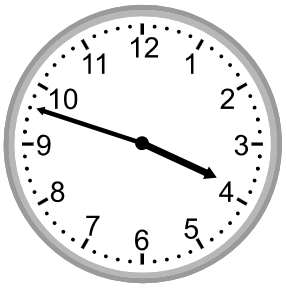

Name

Time to the Nearest Minute: Digital and Analog

Show the time for each clock.

1.
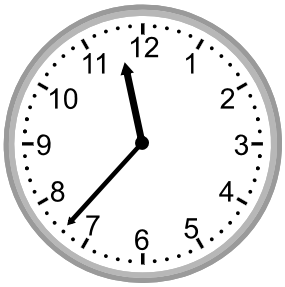
11:37

2.
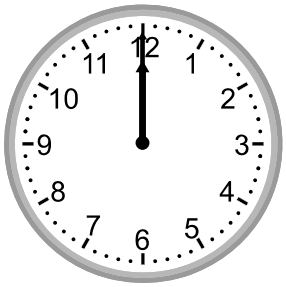
12:00

3.
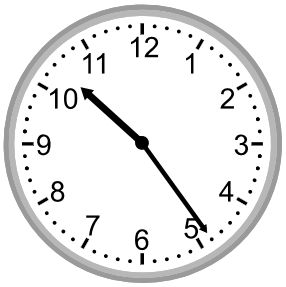
10:24

4.
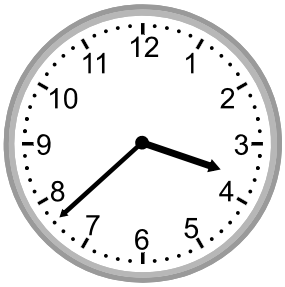
3:38

5.
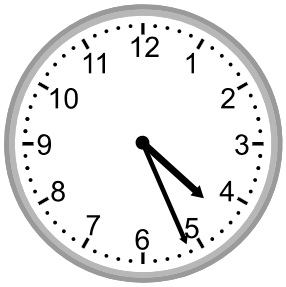
4:26

6.
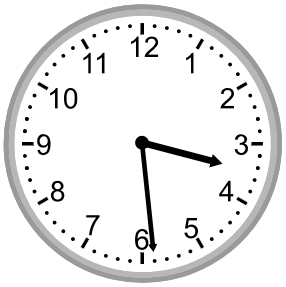
3:29

7.
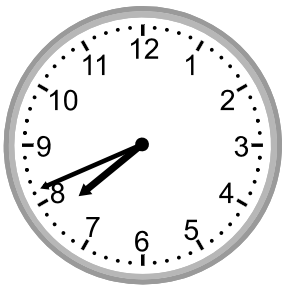
7:41

8.
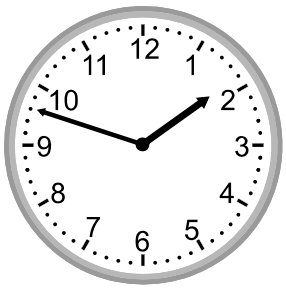
1:48

9.
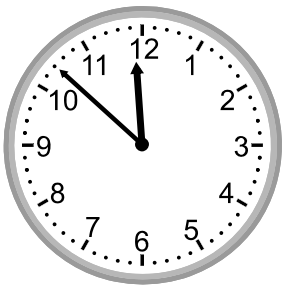
11:52

10.
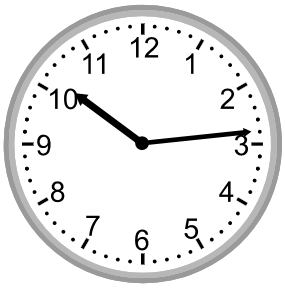
10:14

11.
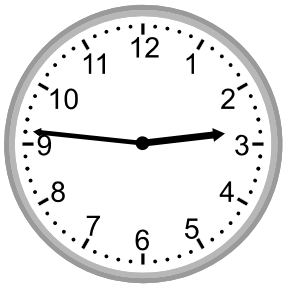
2:46

12.
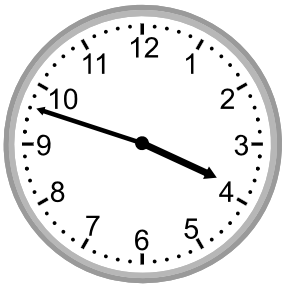
3:48