Name

Time to the Nearest Minute: Digital and Analog

Show the time for each clock.

1. 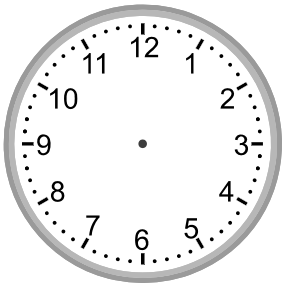

2:16

2. 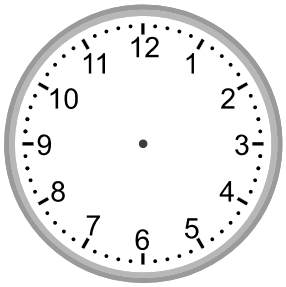

8:06

3. 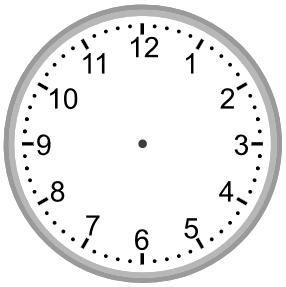

4:06

4. 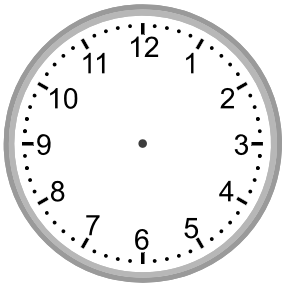

8:26

5. 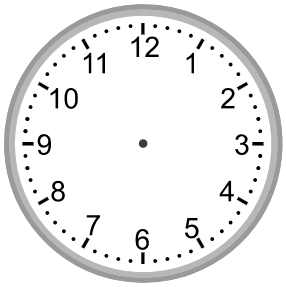

4:00

6. 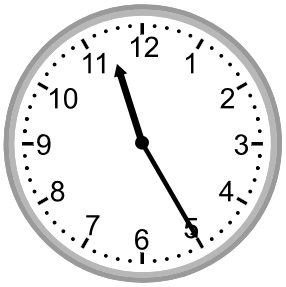

7. 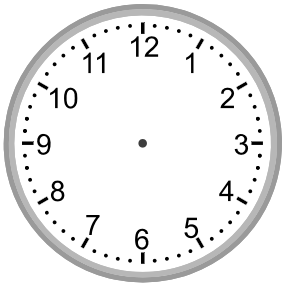

12:07

8. 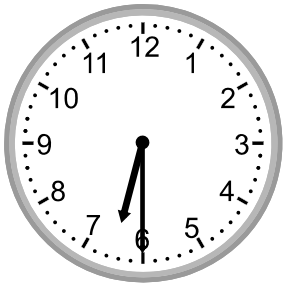

9. 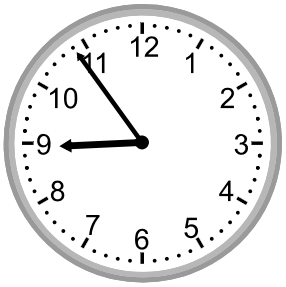

10. 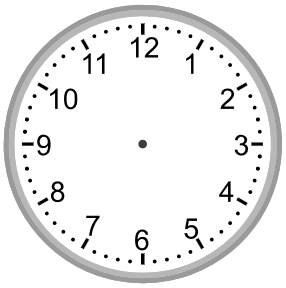

2:51

11. 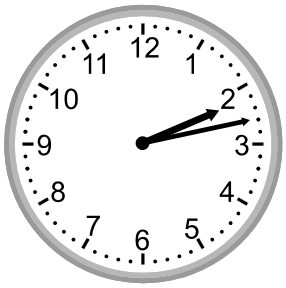

12. 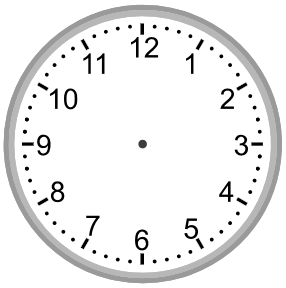

1:29

Name

Time to the Nearest Minute: Digital and Analog

Show the time for each clock.

1.
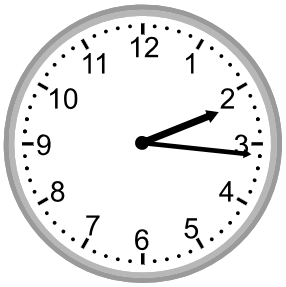
2:16

2.
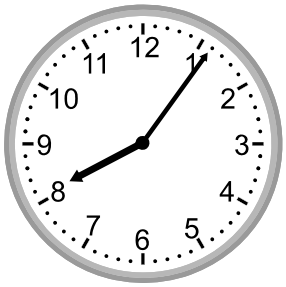
8:06

3.
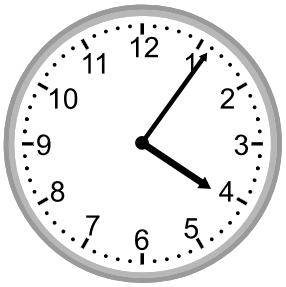
4:06

4.
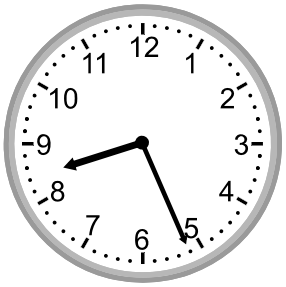
8:26

5.
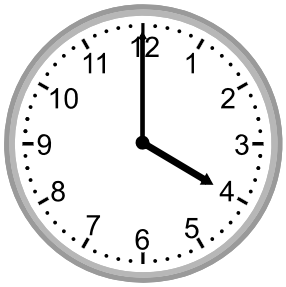
4:00

6.
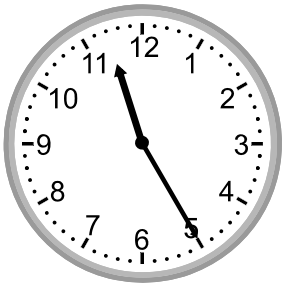
11:25

7.
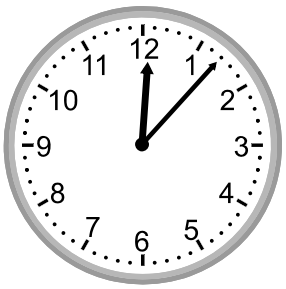
12:07

8.
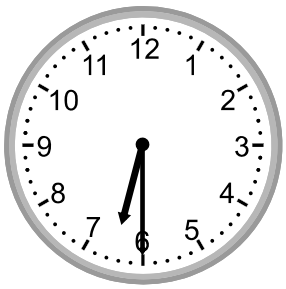
6:30

9.
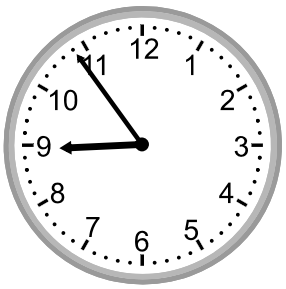
8:54

10.
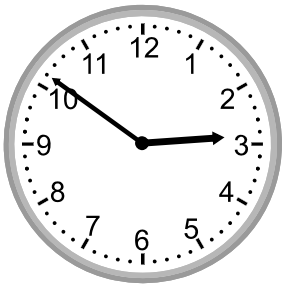
2:51

11.
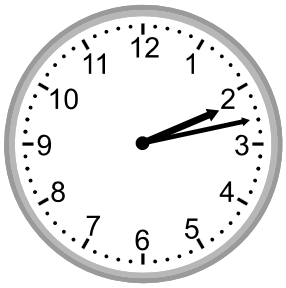
2:13

12.
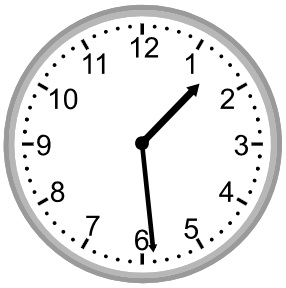
1:29