Name

Time to the Nearest Minute: Digital and Analog

Show the time for each clock.

1. 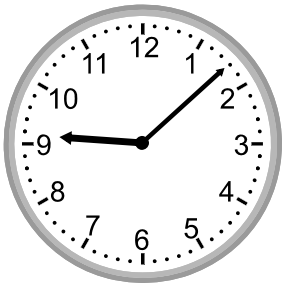

2. 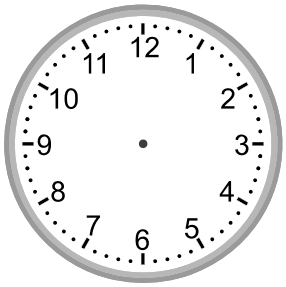

9:04

3. 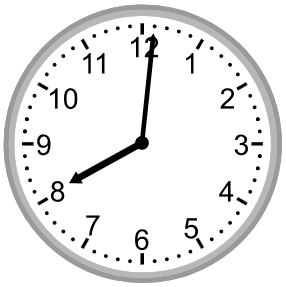

4. 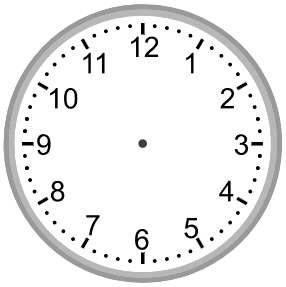

11:54

5. 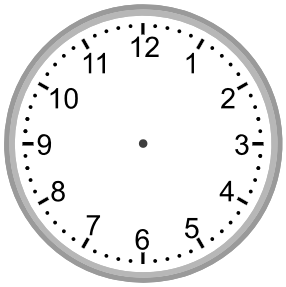

10:23

6. 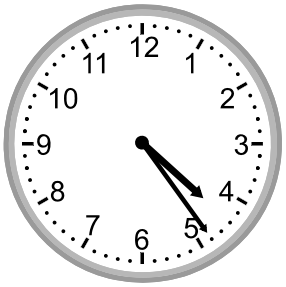

7. 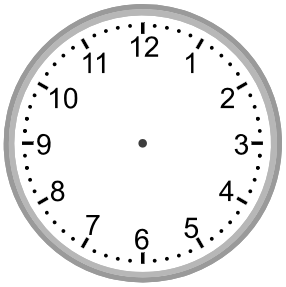

2:29

8. 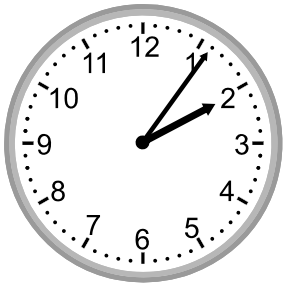

9. 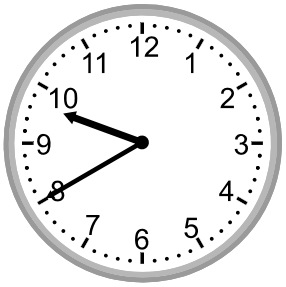

10. 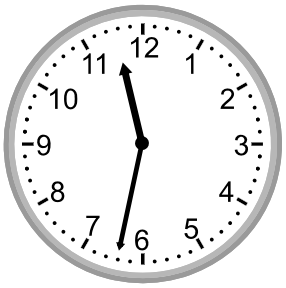

11. 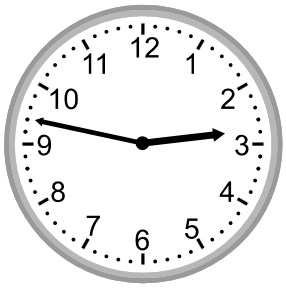

12. 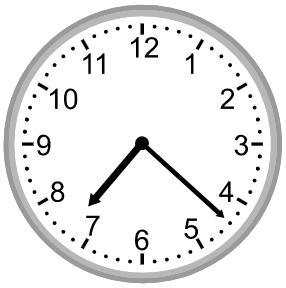

Name

Time to the Nearest Minute: Digital and Analog

Show the time for each clock.

1. 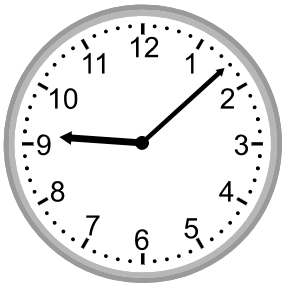

9:08

2. 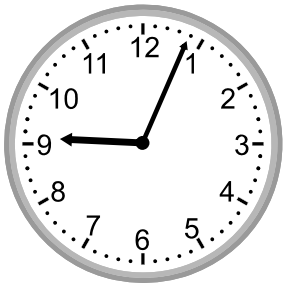

9:04

3. 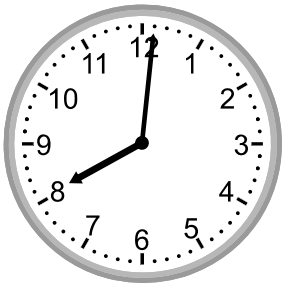

8:01

4. 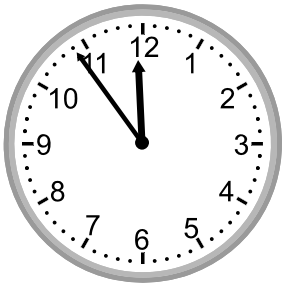

11:54

5. 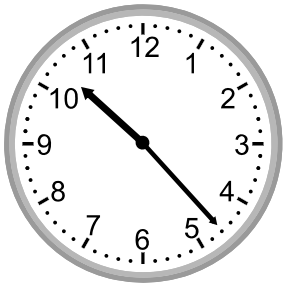

10:23

6. 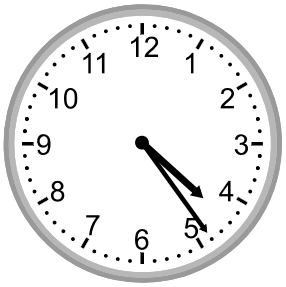

4:24

7. 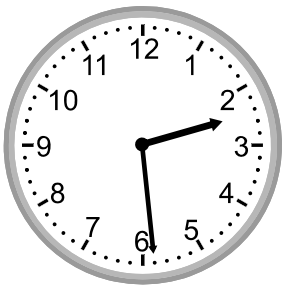

2:29

8. 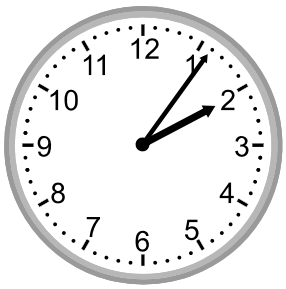

2:06

9. 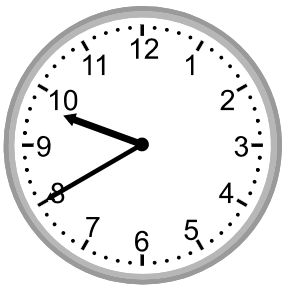

9:40

10. 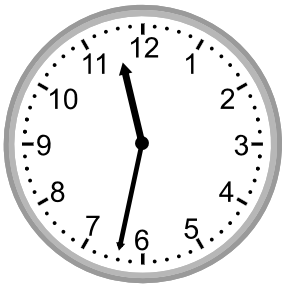

11:32

11. 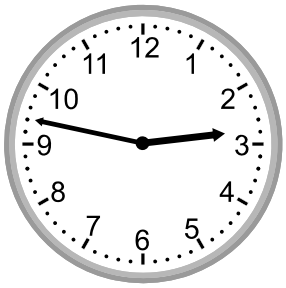

2:47

12. 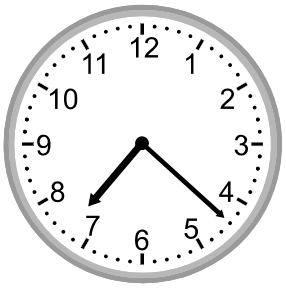

7:22