Name

Time to the Nearest Minute: Digital and Analog

Show the time for each clock.

1. 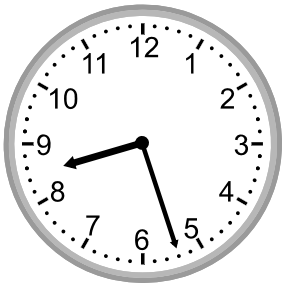

2. 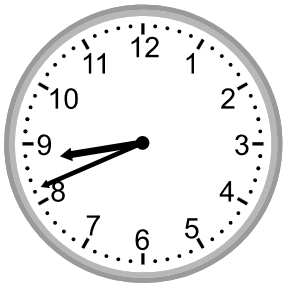

3. 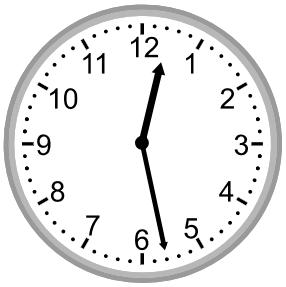

4. 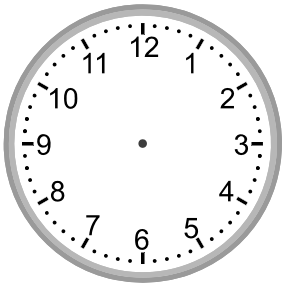

4:04

5. 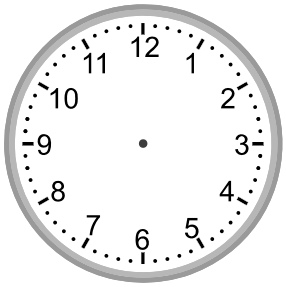

12:46

6. 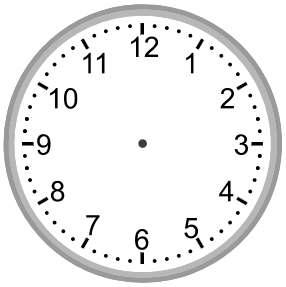

2:54

7. 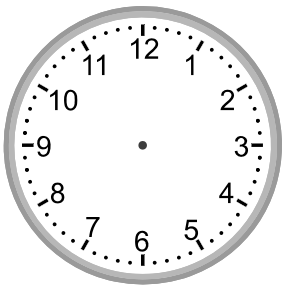

6:49

8. 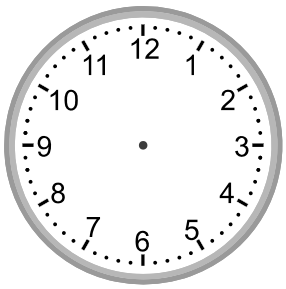

7:51

9. 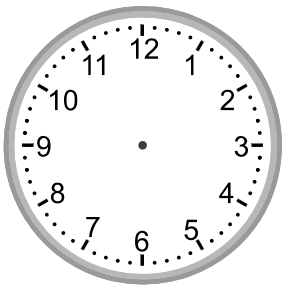

9:47

10. 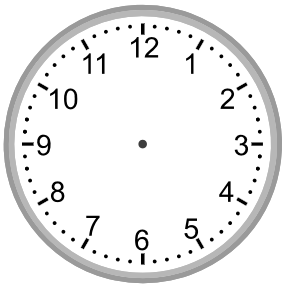

8:38

11. 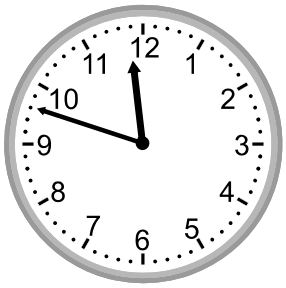

12. 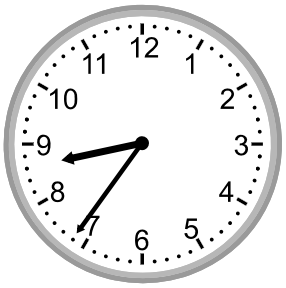

Name

Time to the Nearest Minute: Digital and Analog

Show the time for each clock.

1. 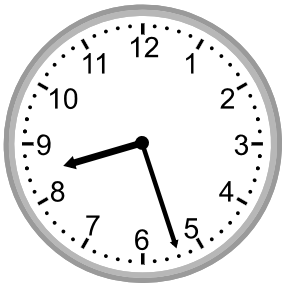

8:27

2. 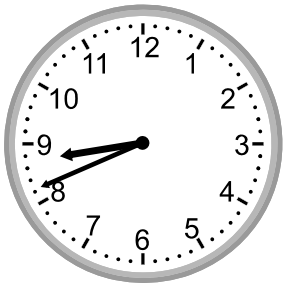

8:41

3. 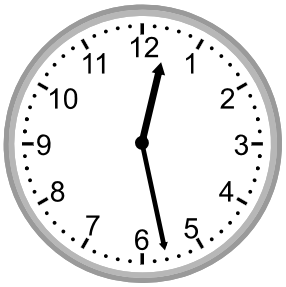

12:28

4. 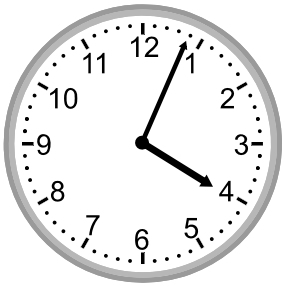

4:04

5. 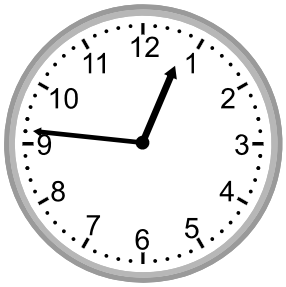

12:46

6. 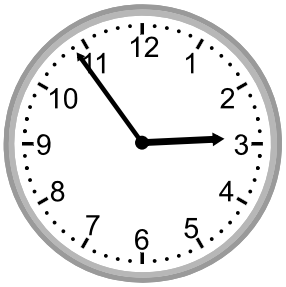

2:54

7. 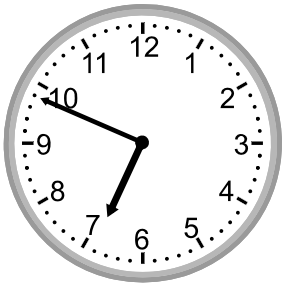

6:49

8. 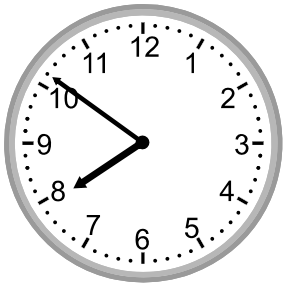

7:51

9. 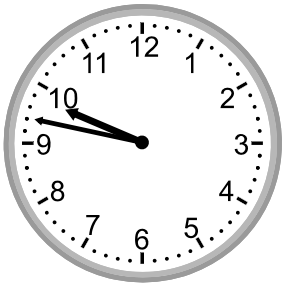

9:47

10. 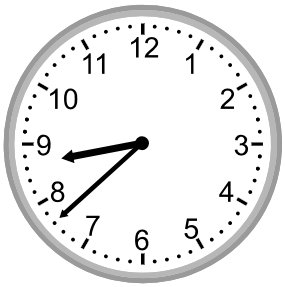

8:38

11. 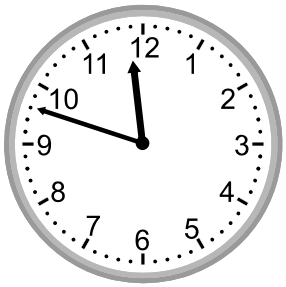

11:48

12. 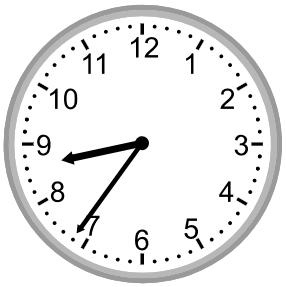

8:36