Name

Time to the Nearest Hour: Digital and Analog

Show the time for each clock.

1. 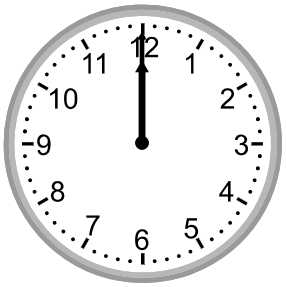

2. 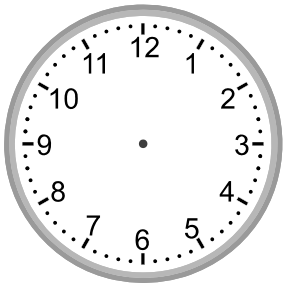

3. 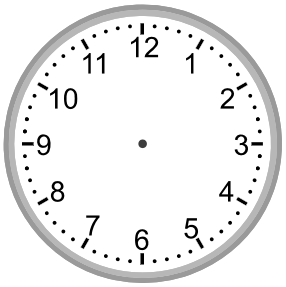

3:00

7:00

4. 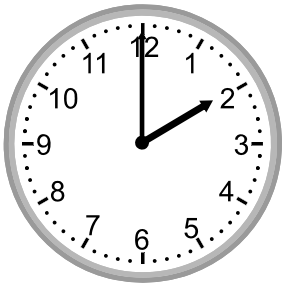

5. 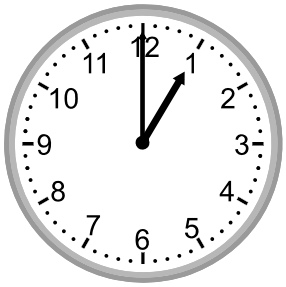

6. 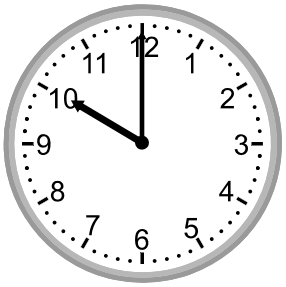

7. 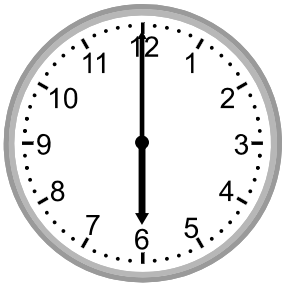

8. 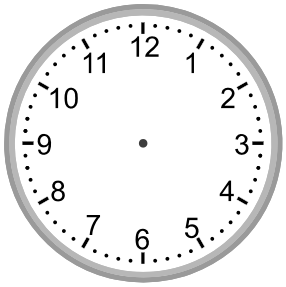

9. 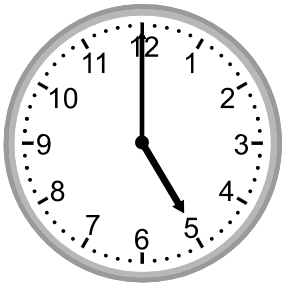

8:00

10. 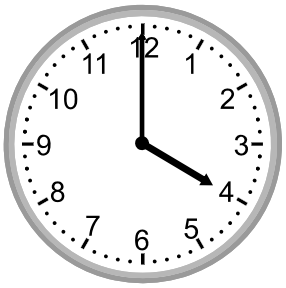

11. 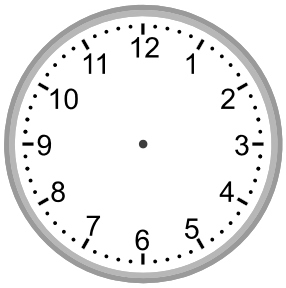

12. 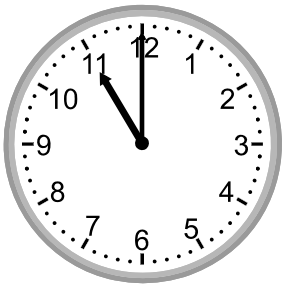

9:00

Name

Time to the Nearest Hour: Digital and Analog

Show the time for each clock.

1. 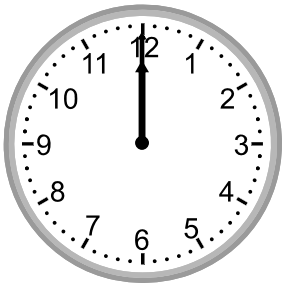

12:00

2. 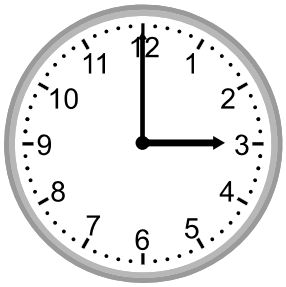

3:00

3. 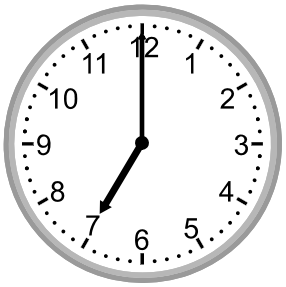

7:00

4. 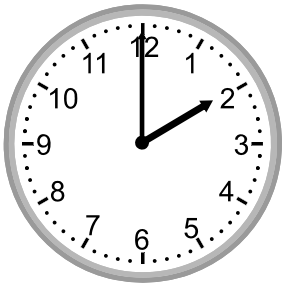

2:00

5. 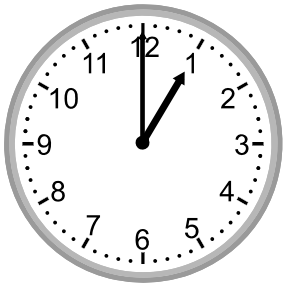

1:00

6. 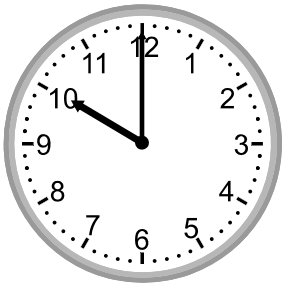

10:00

7. 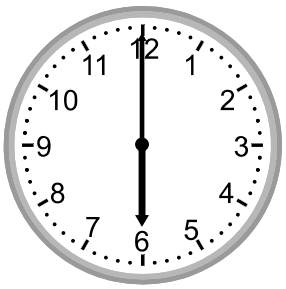

6:00

8. 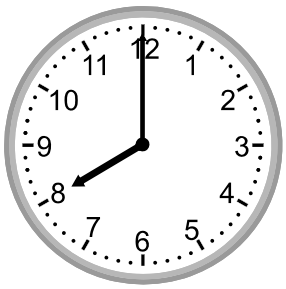

8:00

9. 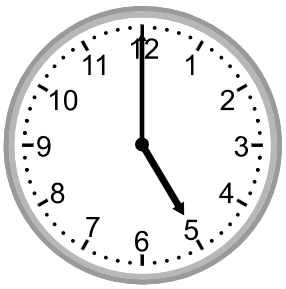

5:00

10. 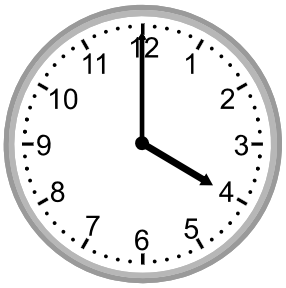

4:00

11. 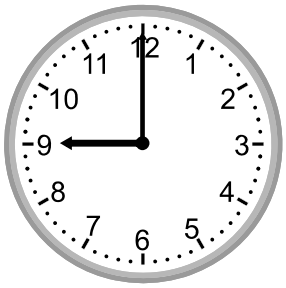

9:00

12. 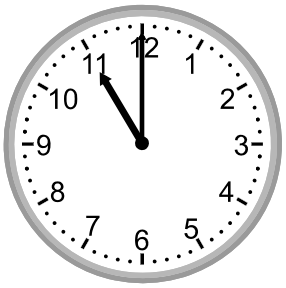

11:00