Name

Time to the Quarter Hour: Digital and Analog

Show the time for each clock.

1. 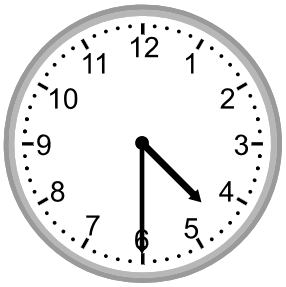

2. 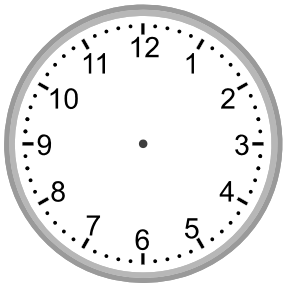

12:45

3. 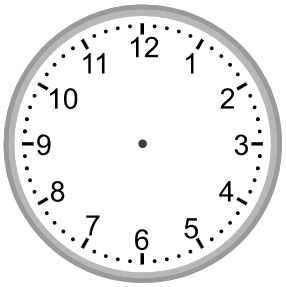

8:30

4. 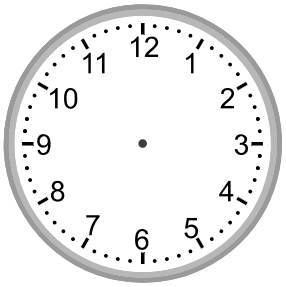

5:15

5. 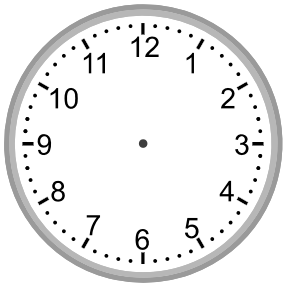

1:00

6. 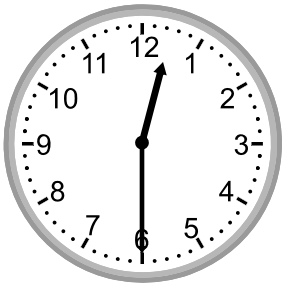

7. 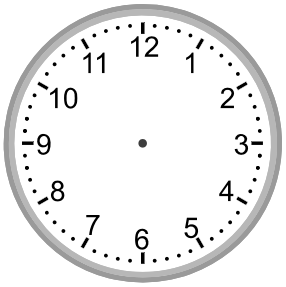

3:15

8. 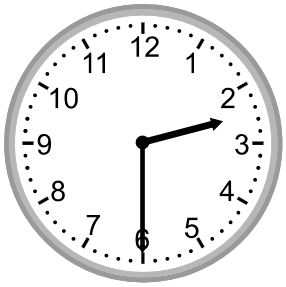

9. 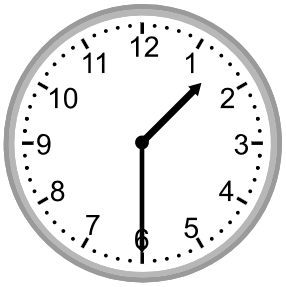

10. 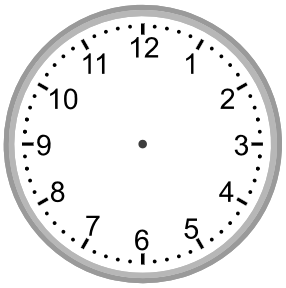

4:15

11. 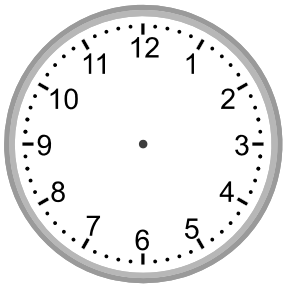

10:00

12. 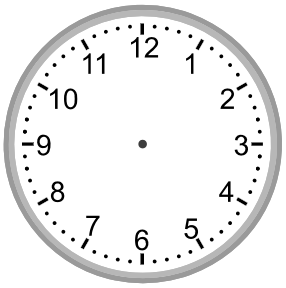

12:00

Name

Time to the Quarter Hour: Digital and Analog

Show the time for each clock.

1. 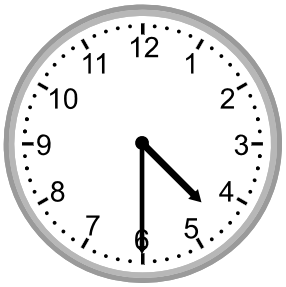

4:30

2. 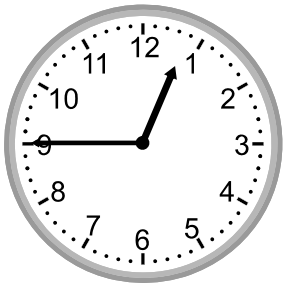

12:45

3. 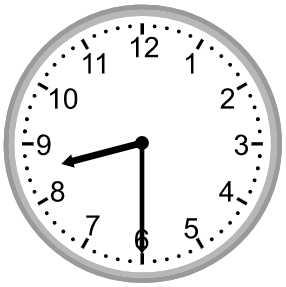

8:30

4. 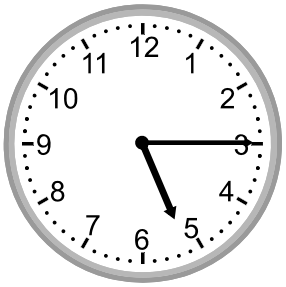

5:15

5. 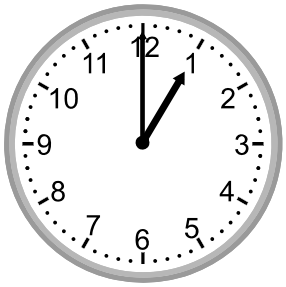

1:00

6. 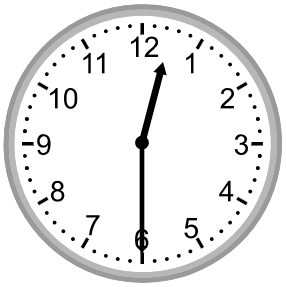

12:30

7. 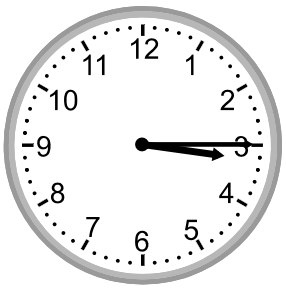

3:15

8. 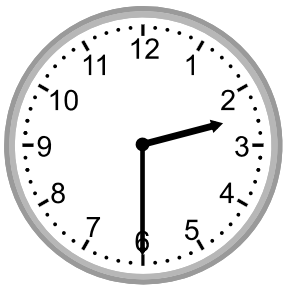

2:30

9. 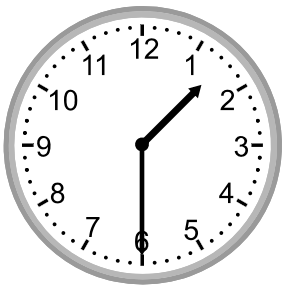

1:30

10. 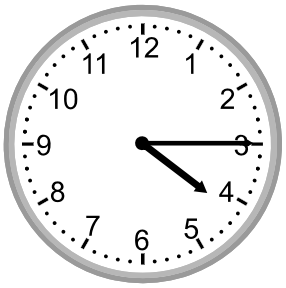

4:15

11. 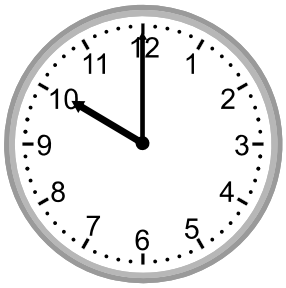

10:00

12. 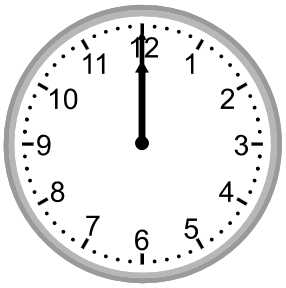

12:00