Name

Time to the Nearest Hour: Digital and Analog

Show the time for each clock.

1. 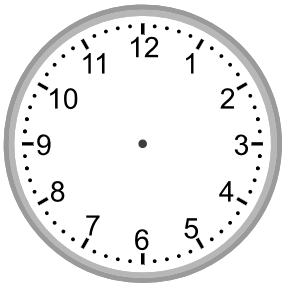

11:00

2. 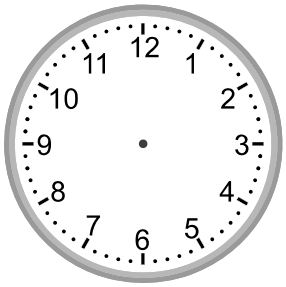

12:00

3. 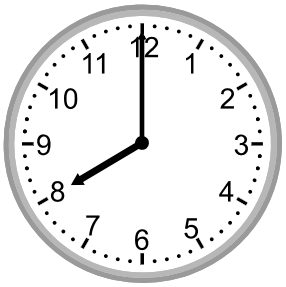

4. 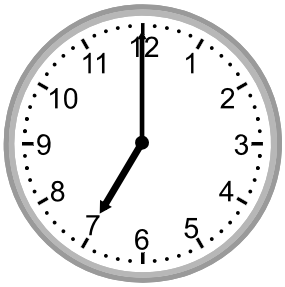

5. 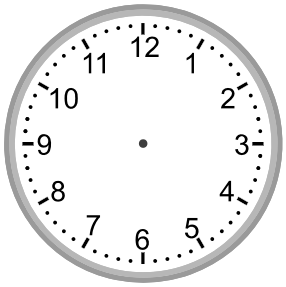

2:00

6. 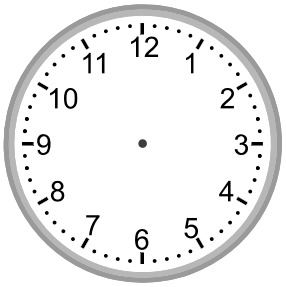

4:00

7. 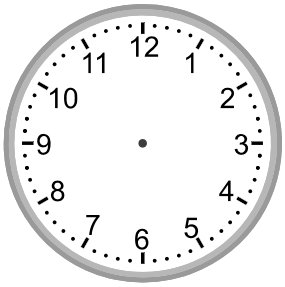

5:00

8. 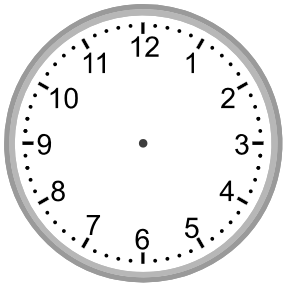

6:00

9. 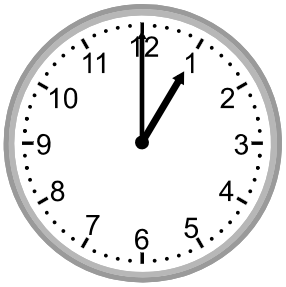

10. 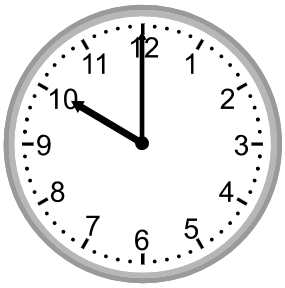

11. 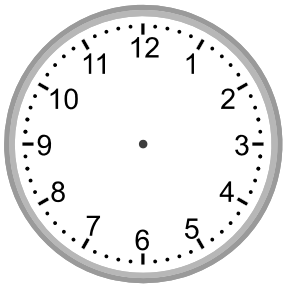

9:00

12. 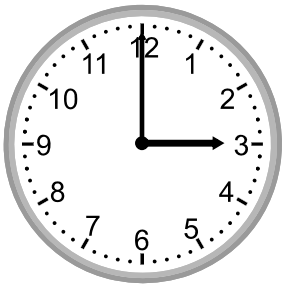

Name

Time to the Nearest Hour: Digital and Analog

Show the time for each clock.

1. 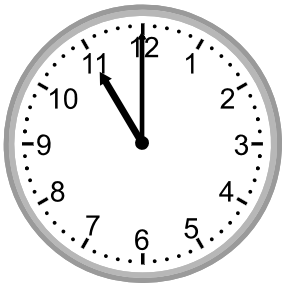

11:00

2. 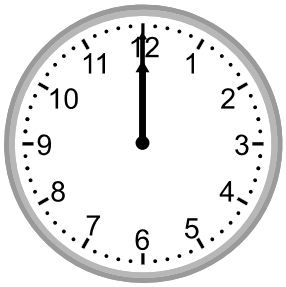

12:00

3. 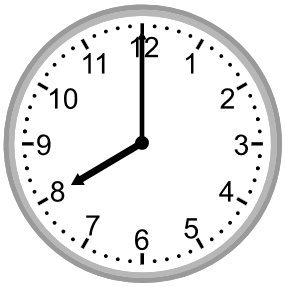

8:00

4. 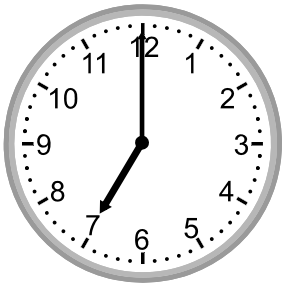

7:00

5. 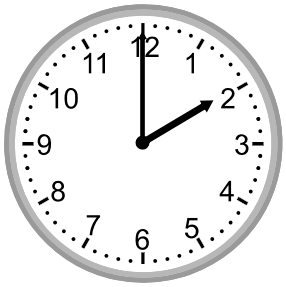

2:00

6. 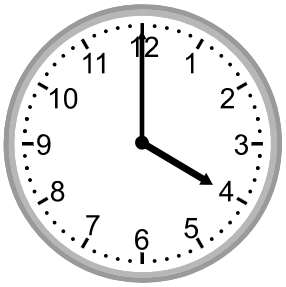

4:00

7. 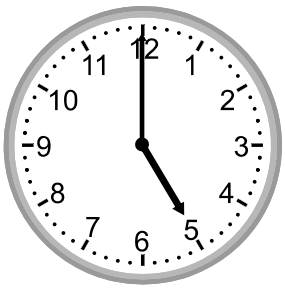

5:00

8. 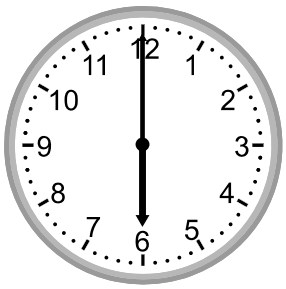

6:00

9. 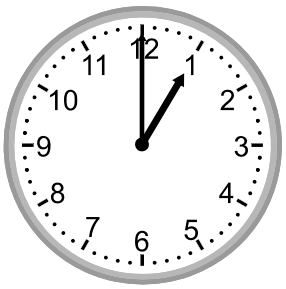

1:00

10. 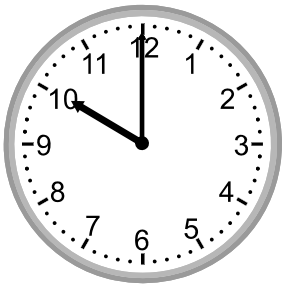

10:00

11. 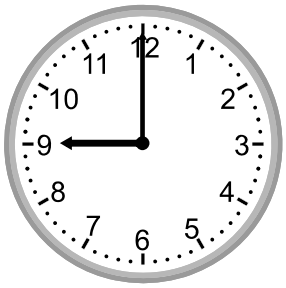

9:00

12. 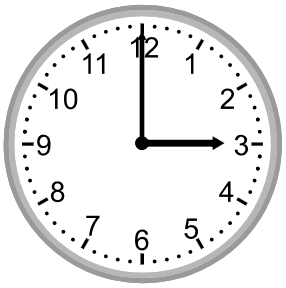

3:00