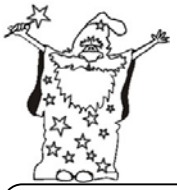

Name:_____

Be a Clock Wizard - Worksheet 10

Print the time to the nearest minute for each clock:

1.
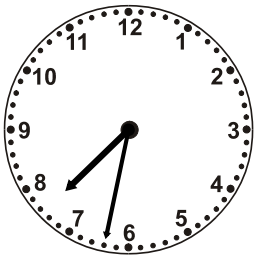

2.
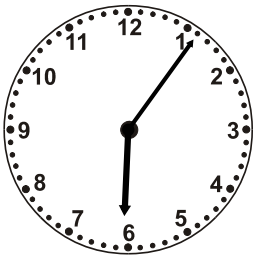

3.
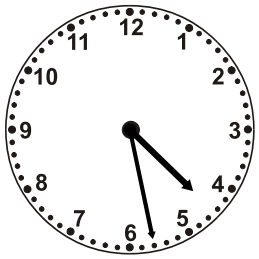

4.
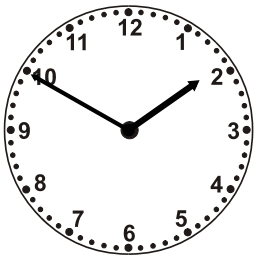

5.
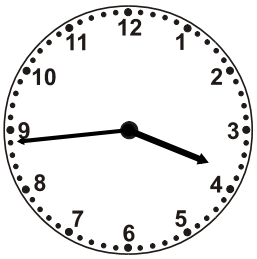

6.
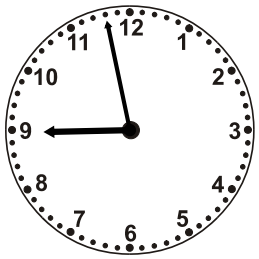

7.
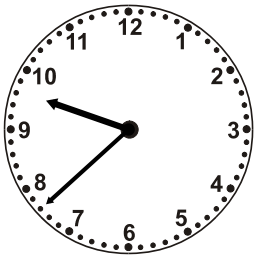

8.
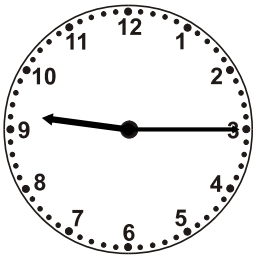

9.
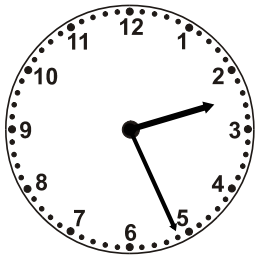

10.
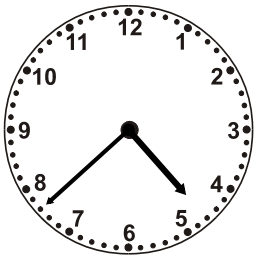

11.
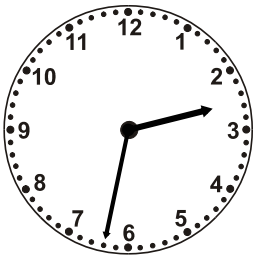

12.
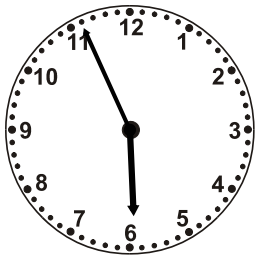

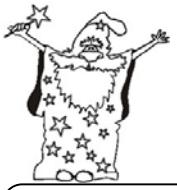

Name:_____

Be a Clock Wizard - Worksheet 10

Print the time to the nearest minute for each clock:

1.
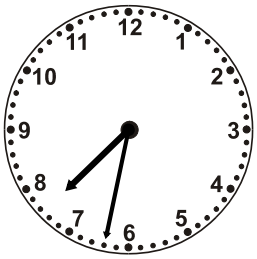
7:32

2.
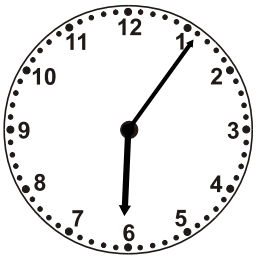
6:06

3.
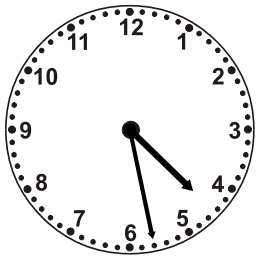
4:28

4.
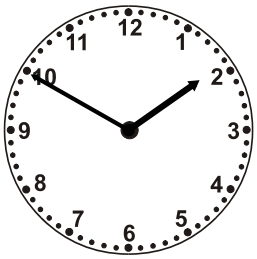
1:50

5.
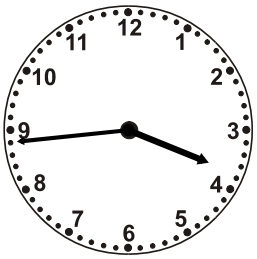
3:44

6.
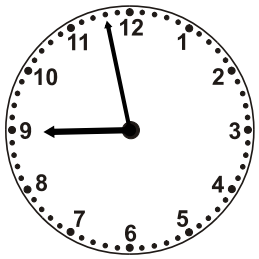
8:58

7.
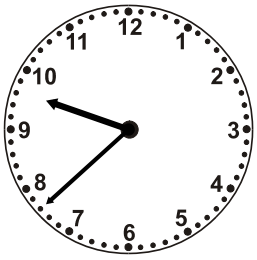
9:38

8.
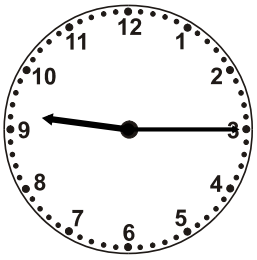
9:15

9.
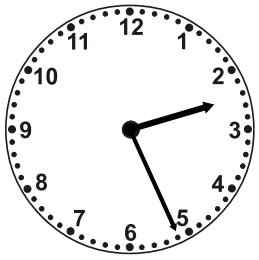
2:26

10.
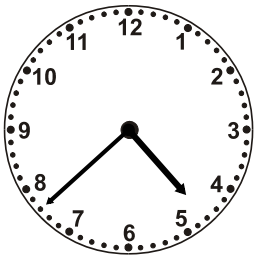
4:38

11.
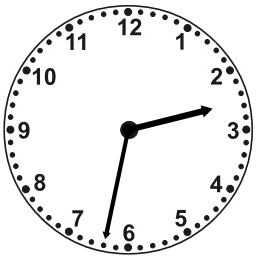
2:32

12.
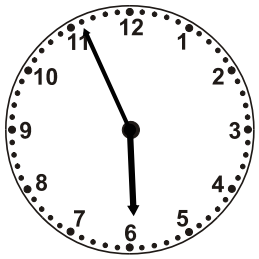
5:56