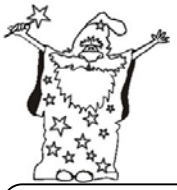

Name:_____

Be a Clock Wizard - Worksheet 7

Print the time to the nearest minute for each clock:

1.
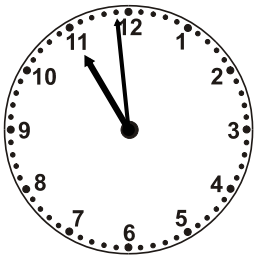

2.
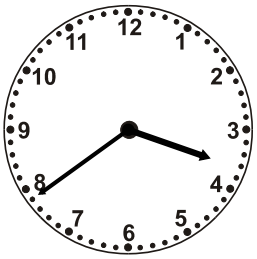

3.
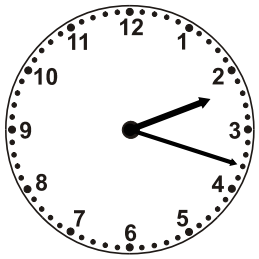

4.
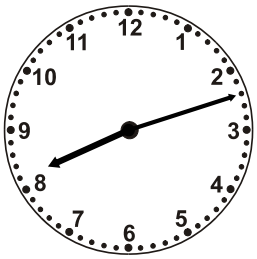

5.
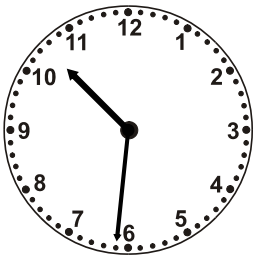

6.
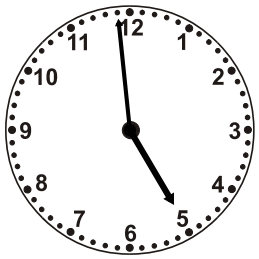

7.
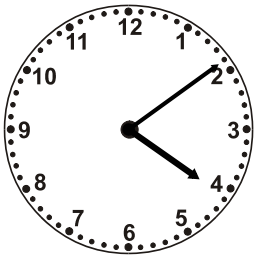

8.
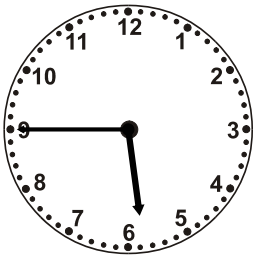

9.
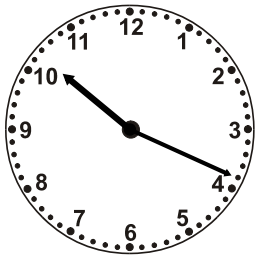

10.
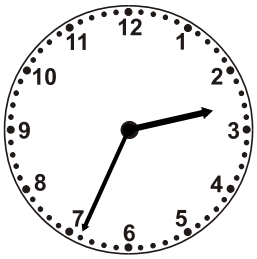

11.
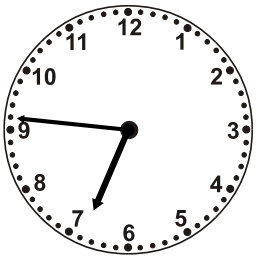

12.
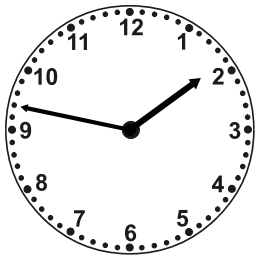

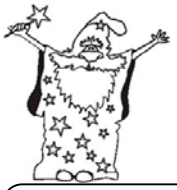

Name:_____

Be a Clock Wizard - Worksheet 7

Print the time to the nearest minute for each clock:

1.

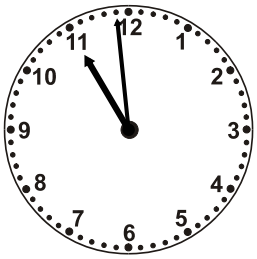

10:59

2.

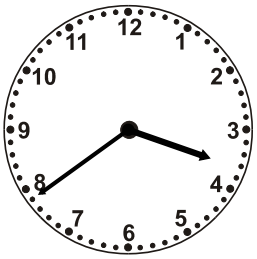

3:39

3.

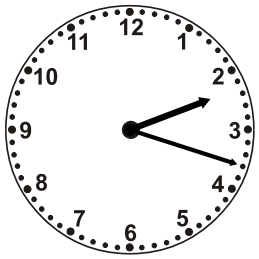

2:18

4.

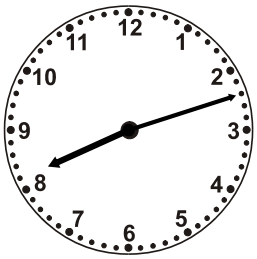

8:12

5.

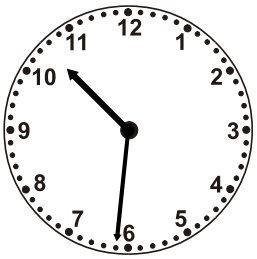

10:31

6.

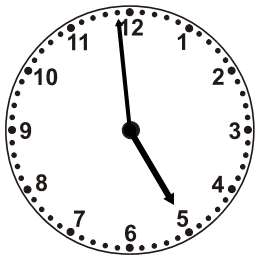

4:59

7.

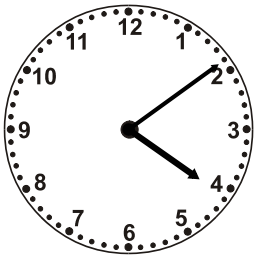

4:09

8.

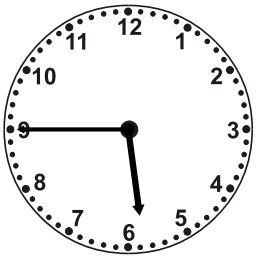

5:45

9.

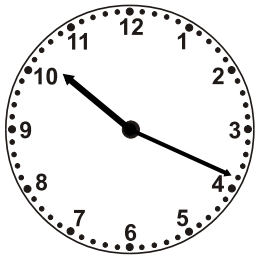

10:19

10.

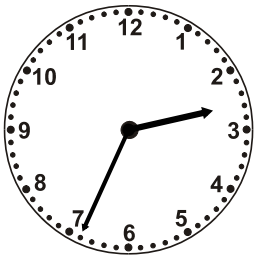

2:34

11.

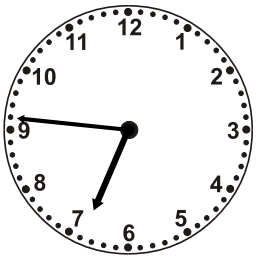

6:46

12.

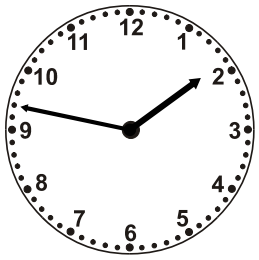

1:47