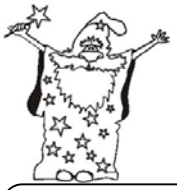

Name:_____

Be a Clock Wizard - Worksheet 6

Print the time to the nearest minute for each clock:

1.

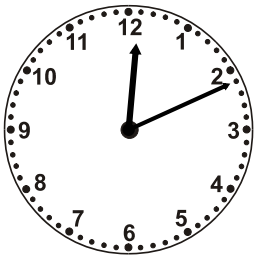

2.

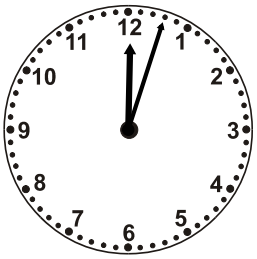

3.

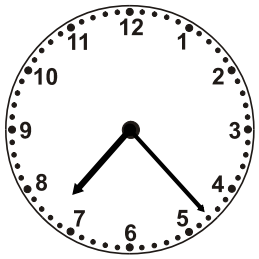

4.

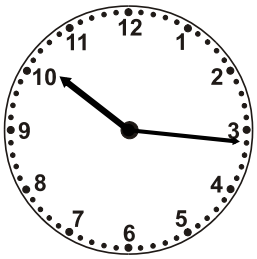

5.

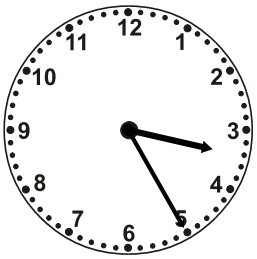

6.

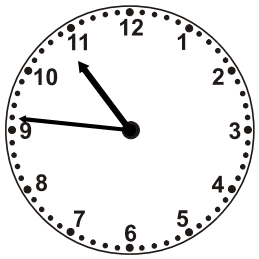

7.

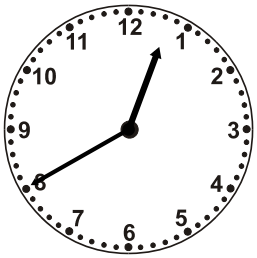

8.

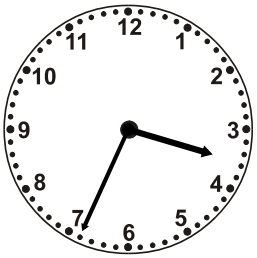

9.

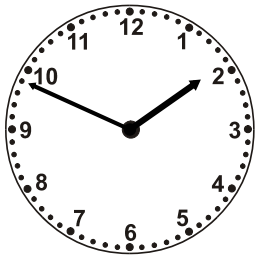

10.

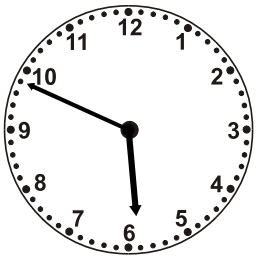

11.

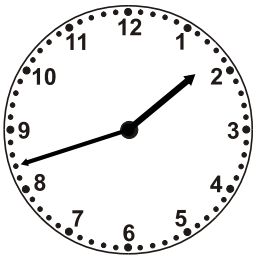

12.

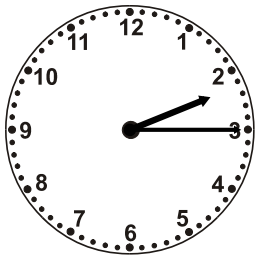

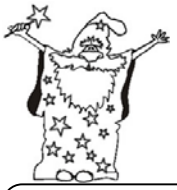

Name:_____

Be a Clock Wizard - Worksheet 6

Print the time to the nearest minute for each clock:

1. 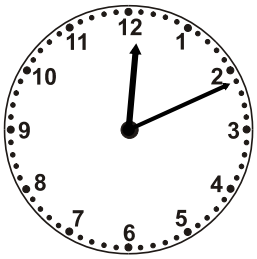

12:11

2. 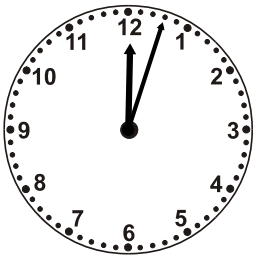

12:03

3. 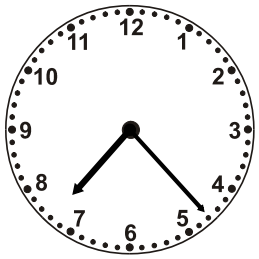

7:23

4. 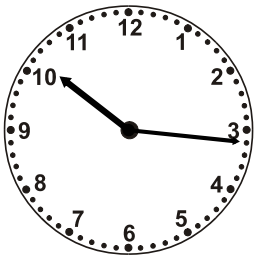

10:16

5. 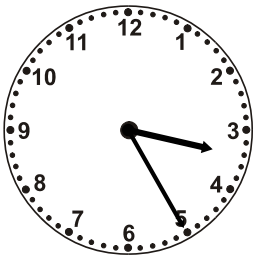

3:25

6. 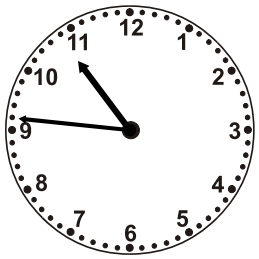

10:46

7. 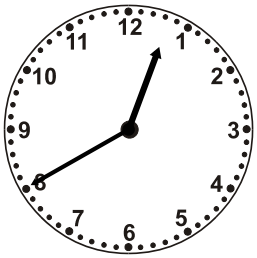

12:40

8. 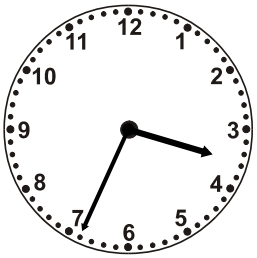

3:34

9. 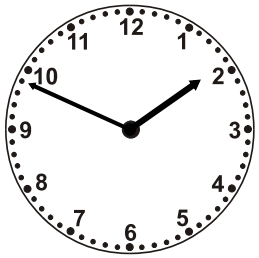

1:49

10. 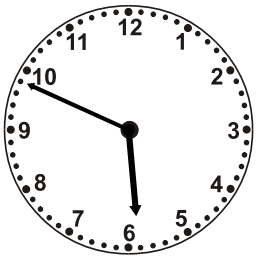

5:49

11. 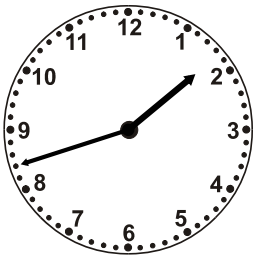

1:42

12. 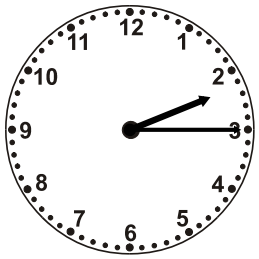

2:15