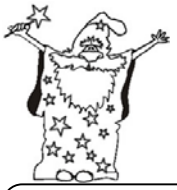

Name:_____

Be a Clock Wizard - Worksheet 5

Print the time to the nearest minute for each clock:

1.

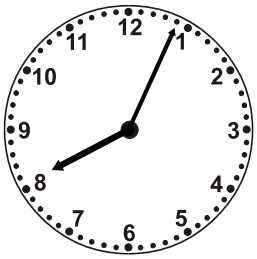

2.

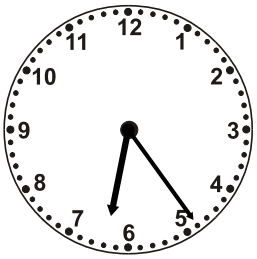

3.

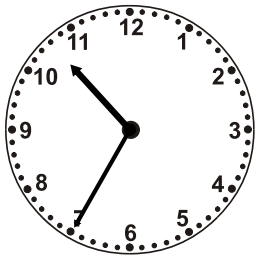

4.

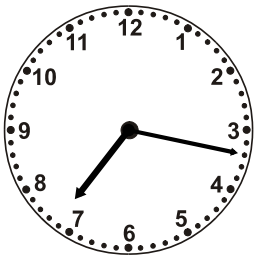

5.

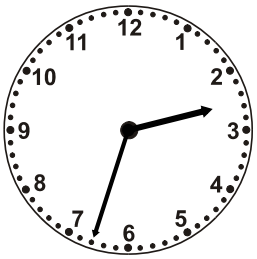

6.

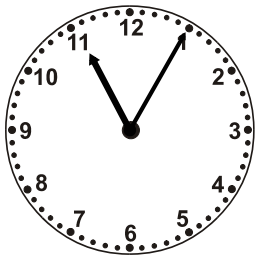

7.

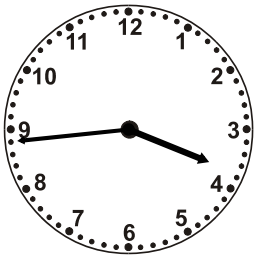

8.

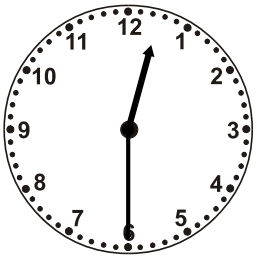

9.

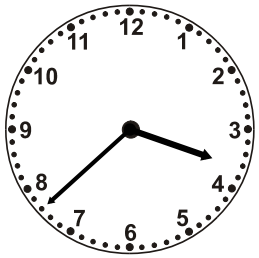

10.

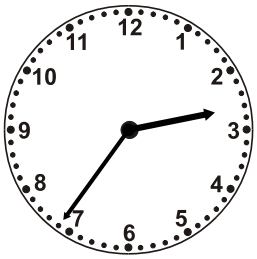

11.

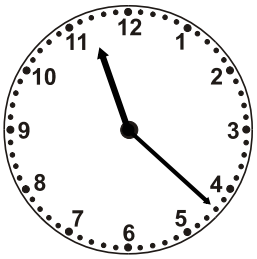

12.

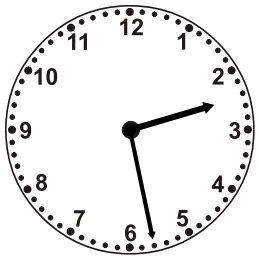

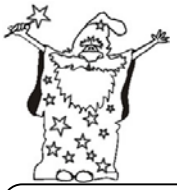

Name:_____

Be a Clock Wizard - Worksheet 5

Print the time to the nearest minute for each clock:

1.
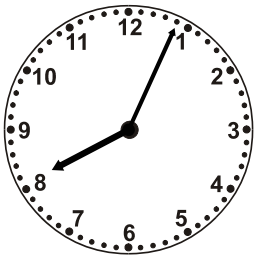
8:04

2.
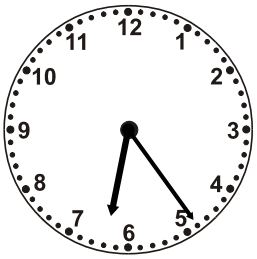
6:24

3.
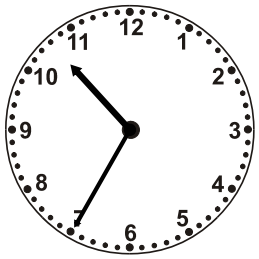
10:35

4.
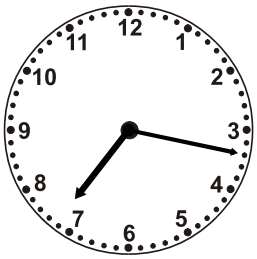
7:17

5.
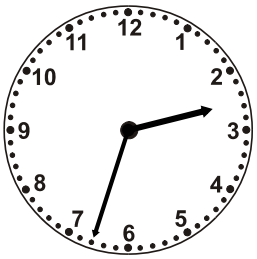
2:33

6.
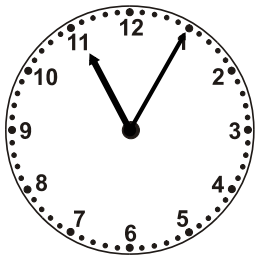
11:05

7.
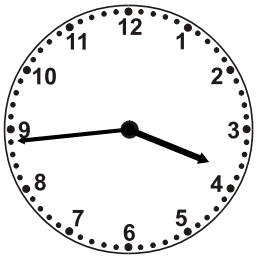
3:44

8.
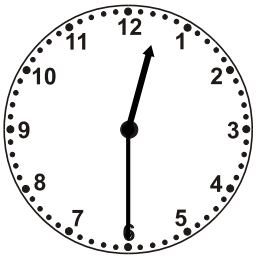
12:30

9.
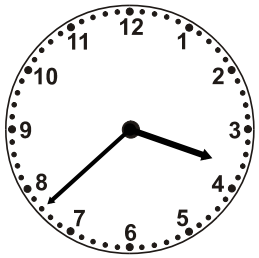
3:38

10.
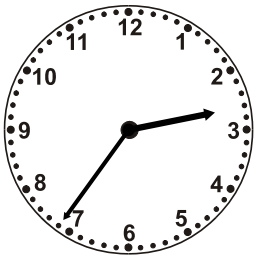
2:36

11.
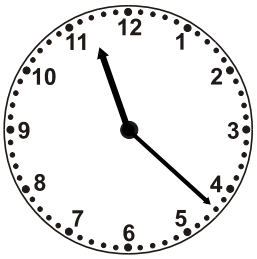
11:22

12.
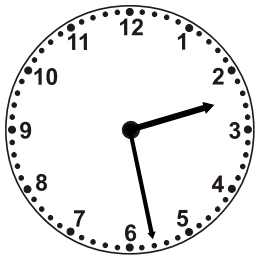
2:28