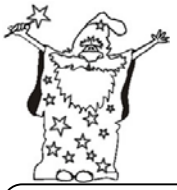

Name:_____

Be a Clock Wizard - Worksheet 4

Print the time to the nearest minute for each clock:

1.

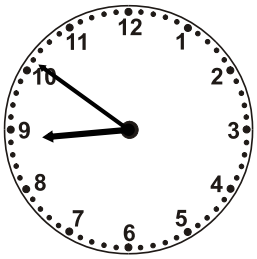

2.

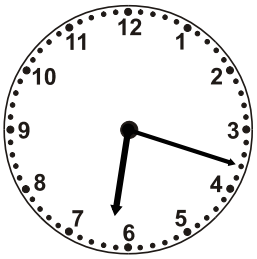

3.

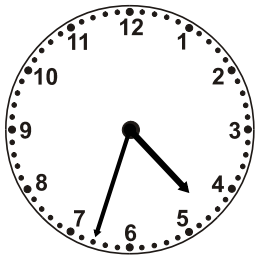

4.

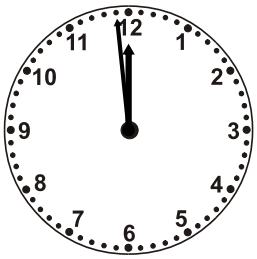

5.

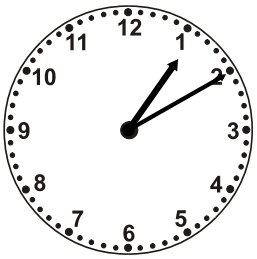

6.

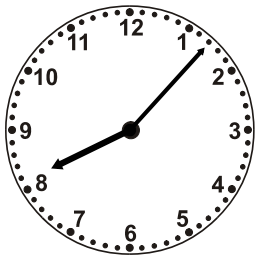

7.

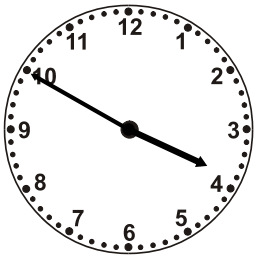

8.

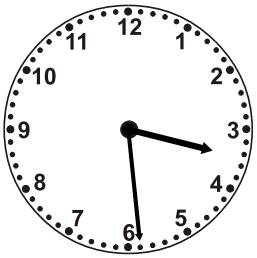

9.

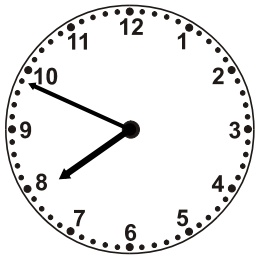

10.

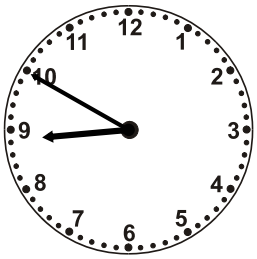

11.

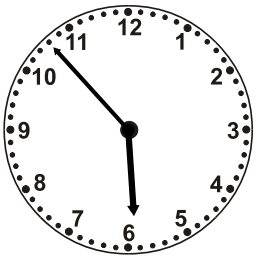

12.

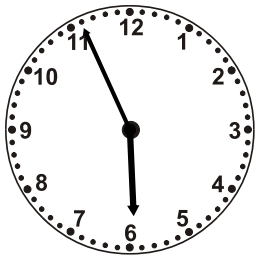