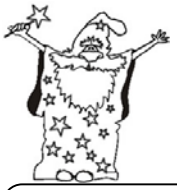

Name:_____

Be a Clock Wizard - Worksheet 1

Print the time to the nearest minute for each clock:

1.

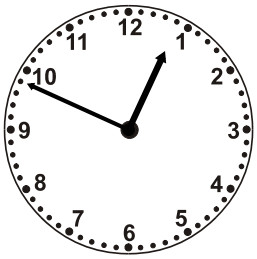

2.

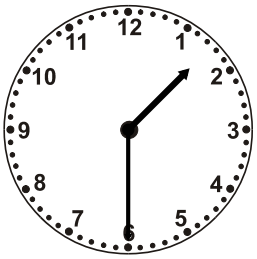

3.

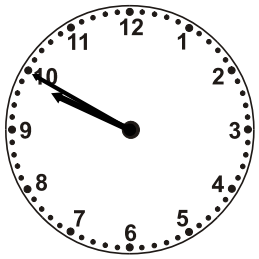

4.

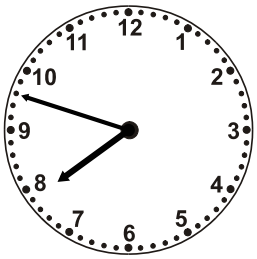

5.

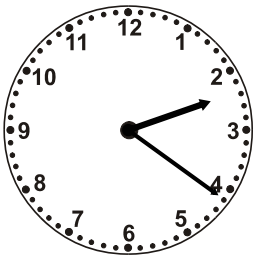

6.

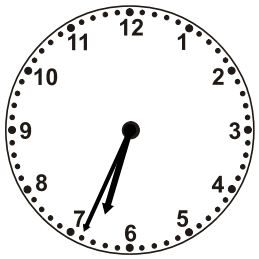

7.

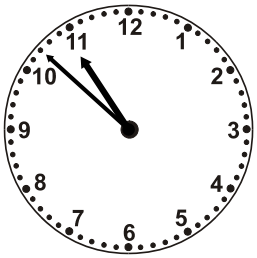

8.

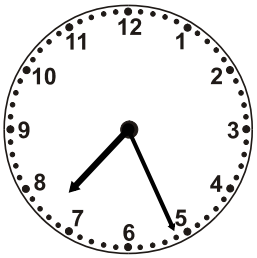

9.

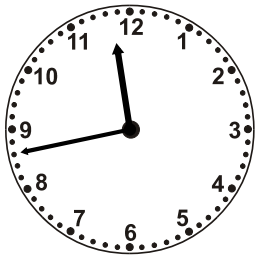

10.

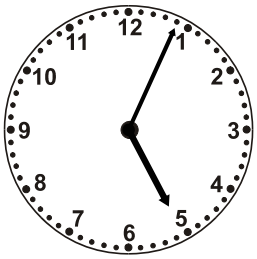

11.

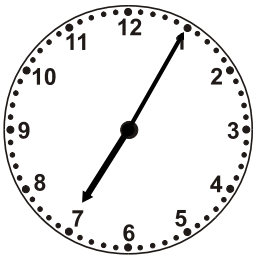

12.

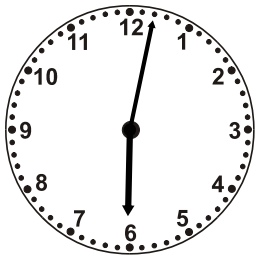

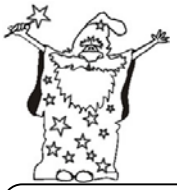

Name:_____

Be a Clock Wizard - Worksheet 1

Print the time to the nearest minute for each clock:

1.
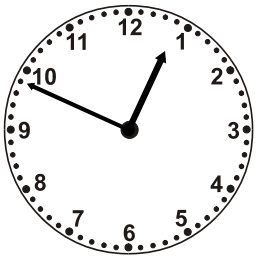
12:49

2.
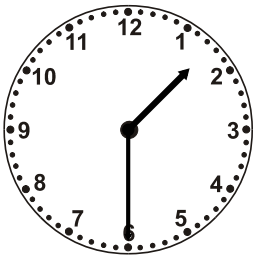
1:30

3.
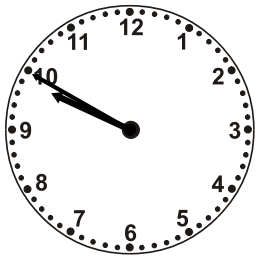
9:50

4.
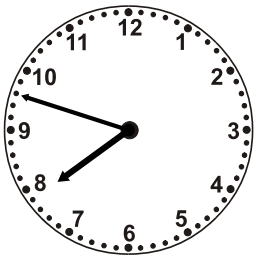
7:48

5.
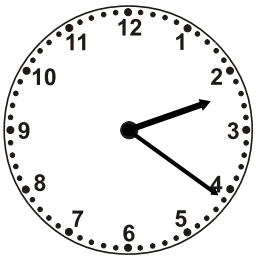
2:21

6.
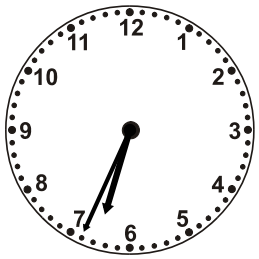
6:34

7.
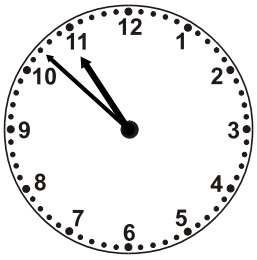
10:52

8.
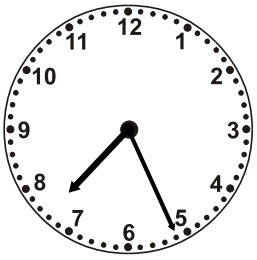
7:26

9.
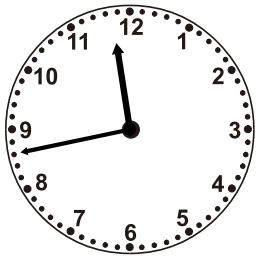
11:43

10.
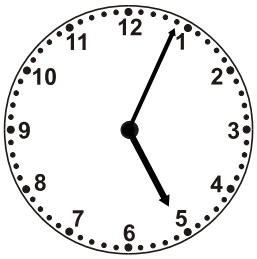
5:04

11.
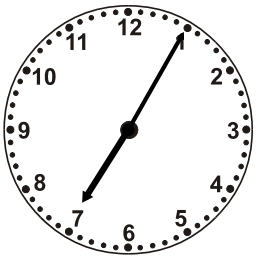
7:05

12.
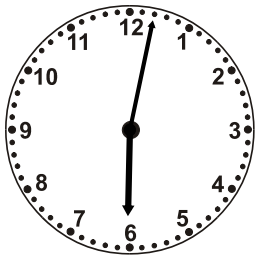
6:02