Name:

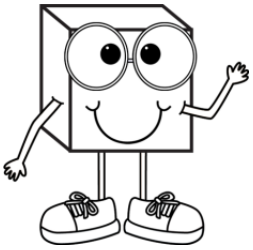

Shade the Fraction in the 100 Blocks

Shade the Fraction:

1. 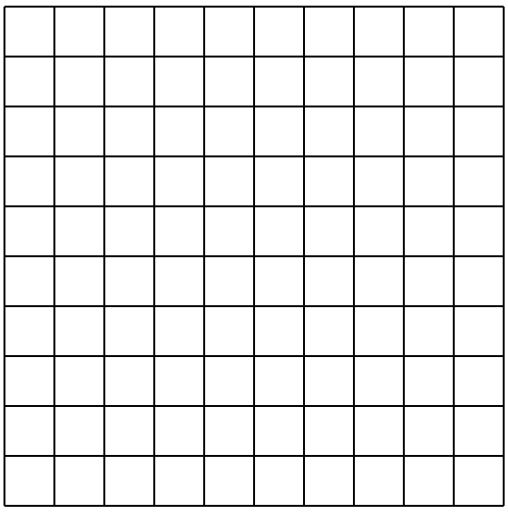 $= \frac{18}{25}$

2. 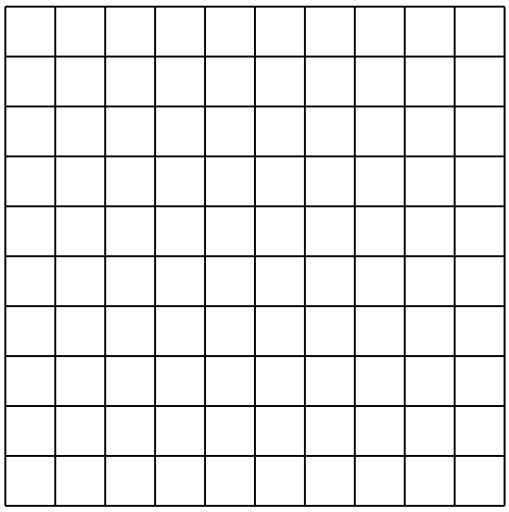 $= \frac{11}{100}$

3. 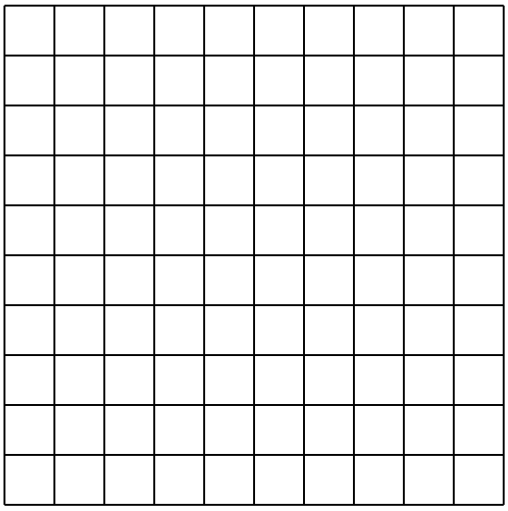 $= \frac{27}{100}$

4. 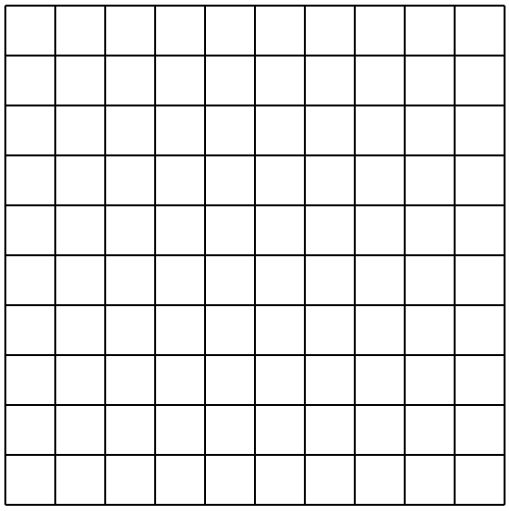 $= \frac{13}{25}$

© https://worksheetplace.com Image: Scrappindoodles.ca

Score: /4

Name:

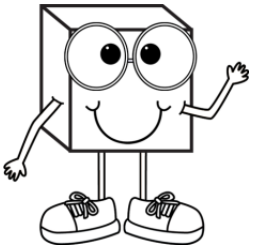

Shade the Fraction in the 100 Blocks

Shade the Fraction:

1. 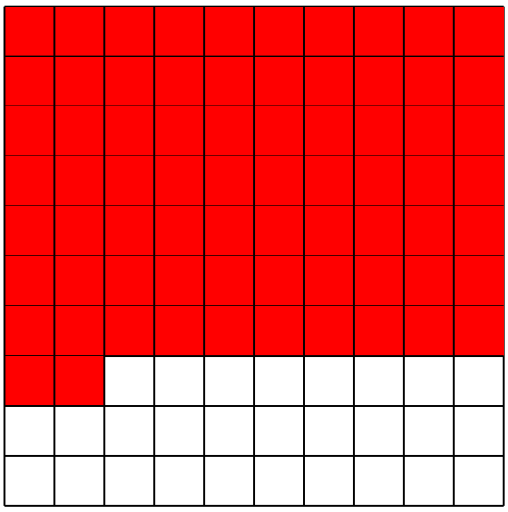 $= \frac{18}{25}$

2. 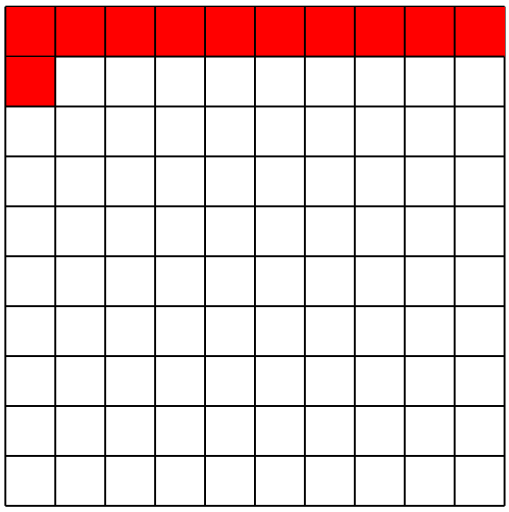 $= \frac{11}{100}$

3. 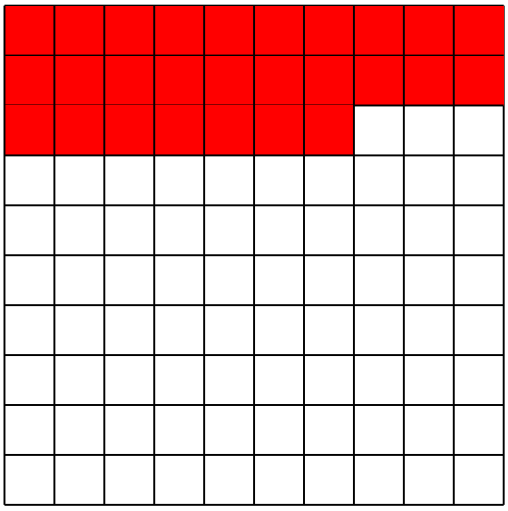 $= \frac{27}{100}$

4. 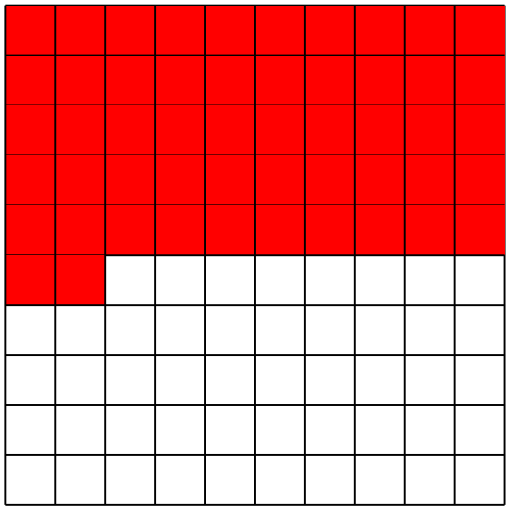 $= \frac{13}{25}$

© https://worksheetplace.com Image: Scrappindoodles.ca

Score: /4