Name:

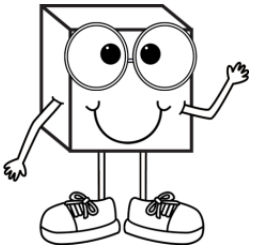

Shade the Fraction in the 100 Blocks

Shade the Fraction:

1. 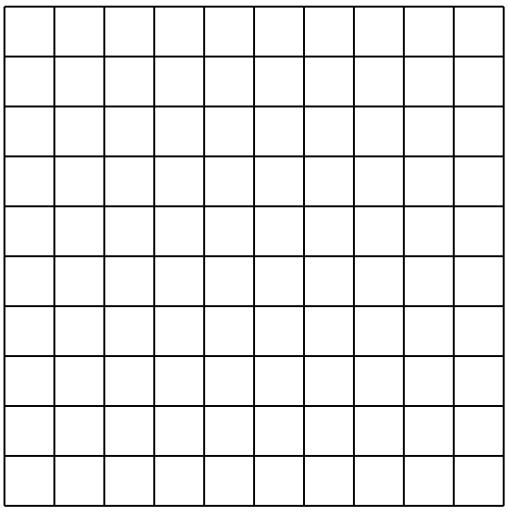 $= \frac{3}{50}$

2. 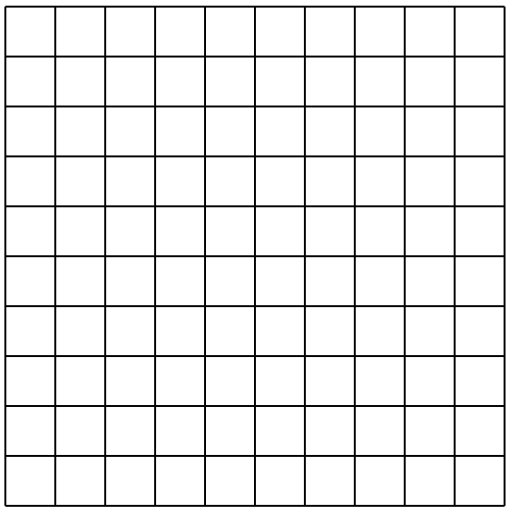 $= \frac{13}{20}$

3. 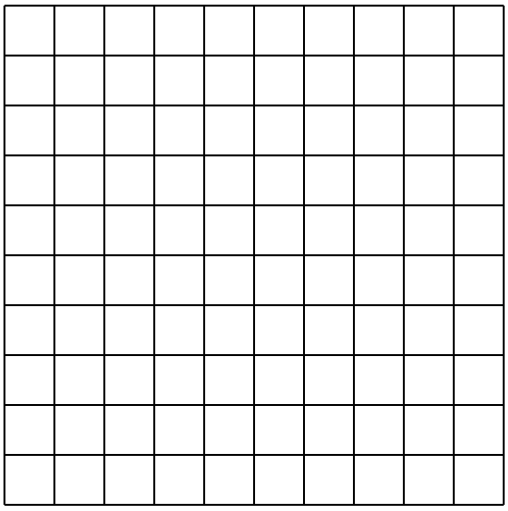 $= \frac{19}{100}$

4. 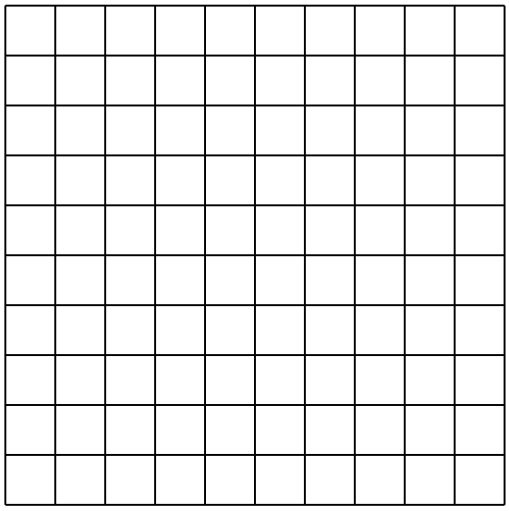 $= \frac{41}{100}$

© https://worksheetplace.com Image: Scrappindoodles.ca

Score: /4

Name:

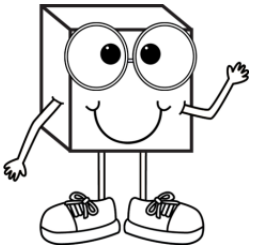

Shade the Fraction in the 100 Blocks

Shade the Fraction:

1. 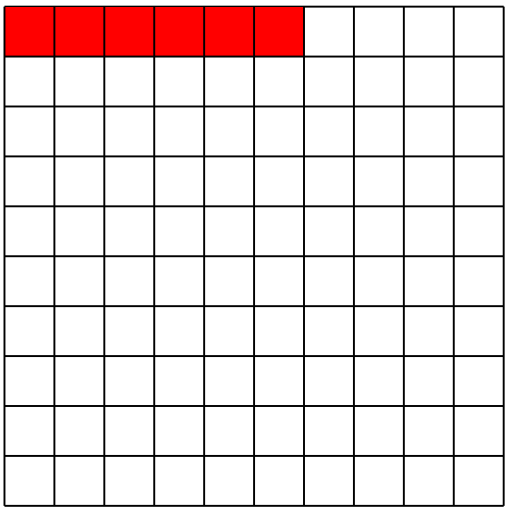 $= \frac{3}{50}$

2. 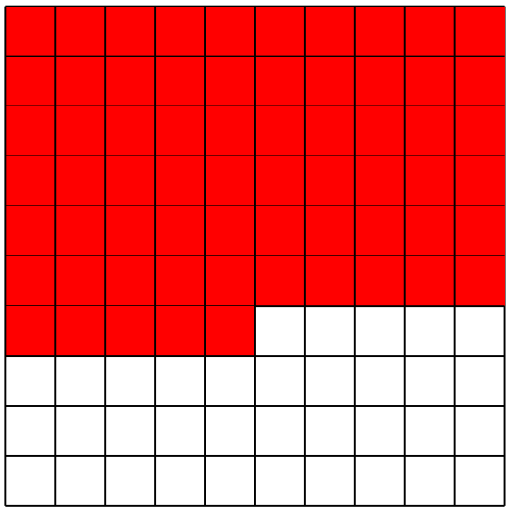 $= \frac{13}{20}$

3. 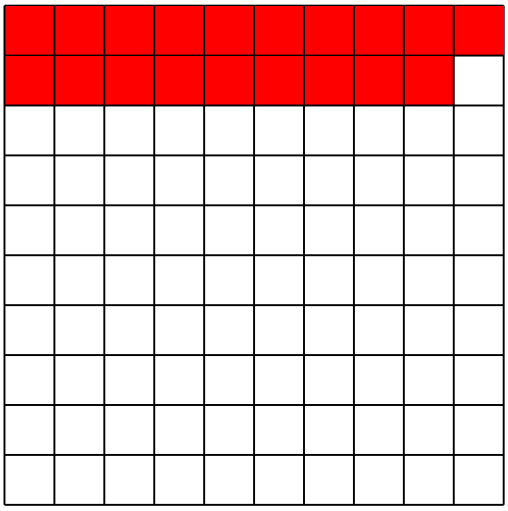 $= \frac{19}{100}$

4. 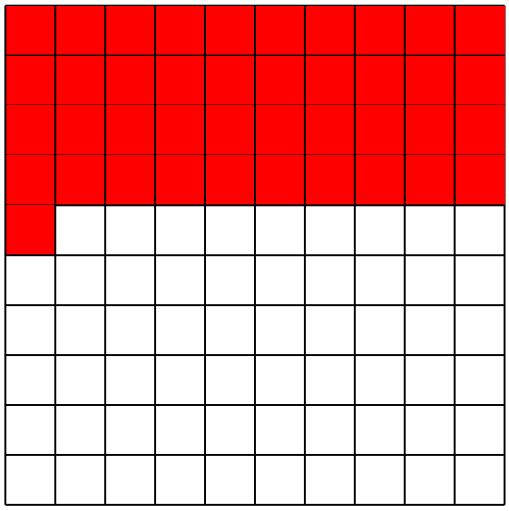 $= \frac{41}{100}$

© https://worksheetplace.com Image: Scrappindoodles.ca

Score: /4