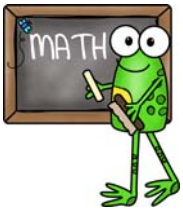

Name

How Many Sides? Vertices?

Name the Polygon and show how many sides and vertices it has.

1.

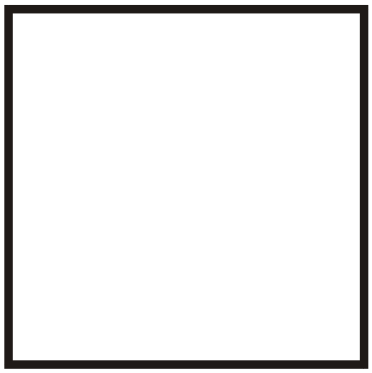

2.

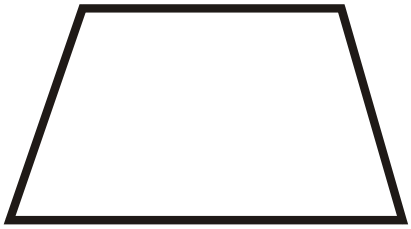

3.

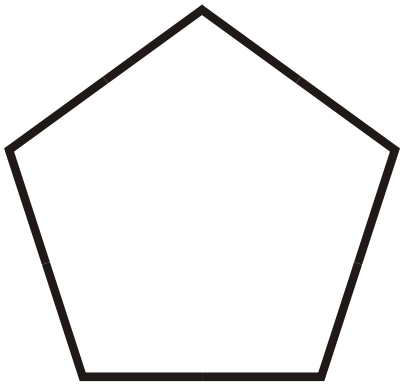

4.

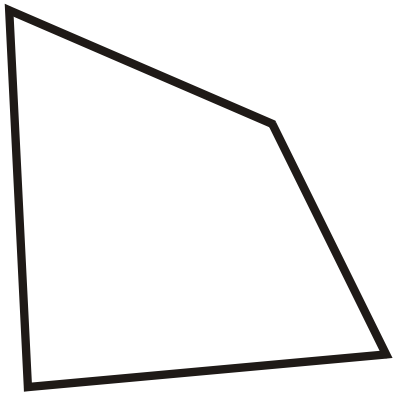

5.

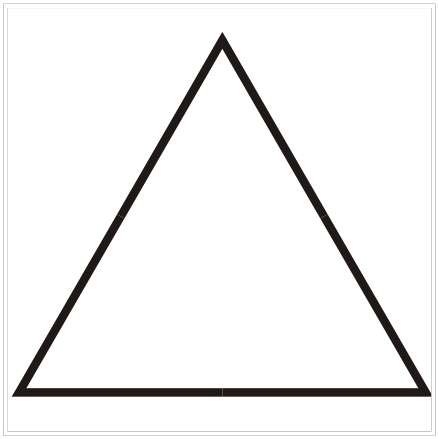

6.

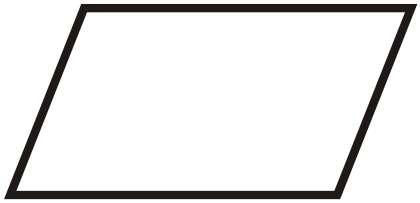

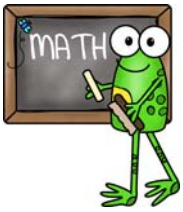

Name

How Many Sides? Vertices?

Name the Polygon and show how many sides and vertices it has.

1.

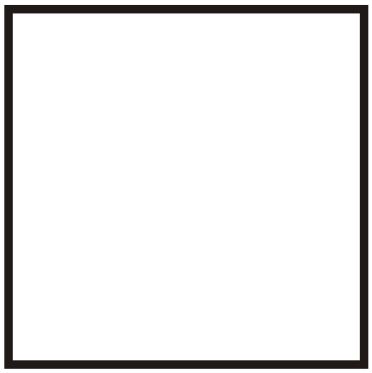

Square S=4 V=4

2.

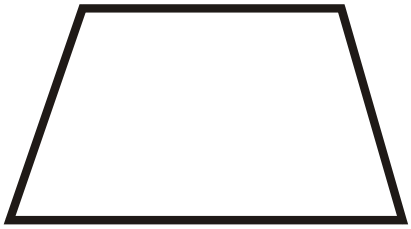

Trapezoid S=4 V=4

3.

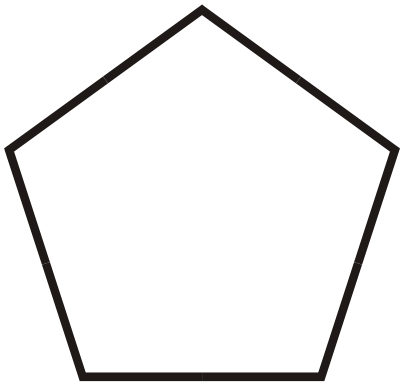

Regular Pentagon S=5 V=5

4.

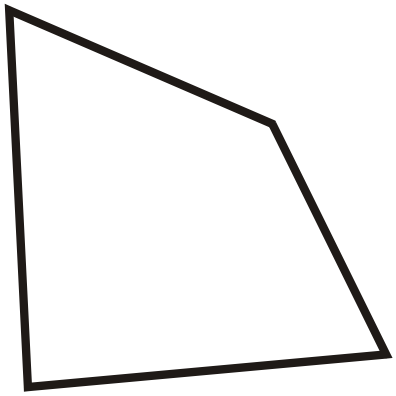

Irregular Quadrilateral S=4 V=4

5.

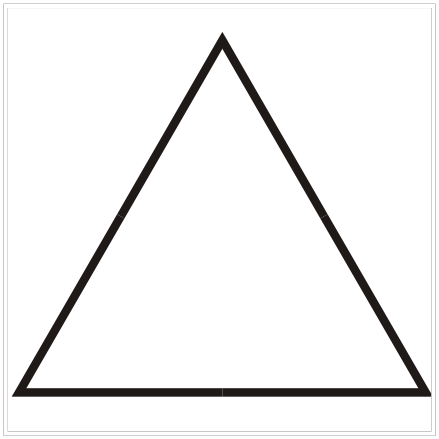

Equilateral Triangle S=3 V=3

6.

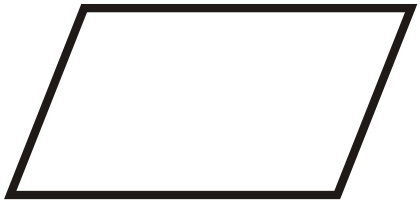

Parallelogram S=4 V=4