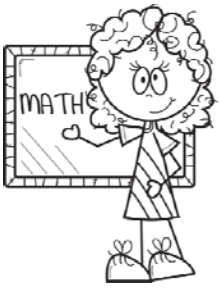

Name:

Plotting Decimals

Look carefully at the numberline and determine where each number should be placed:

Identify where each set of points should be placed on the number lines below.

1.

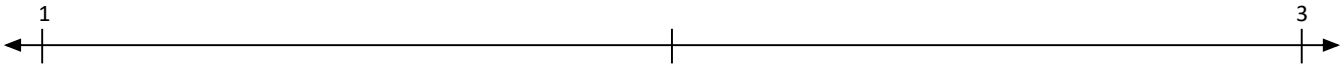

2.7 1.8 1.2 1.4

2.

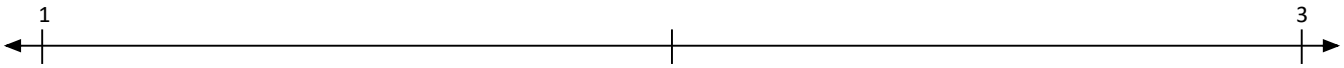

2.7 1.3 2.2 2.5

3.

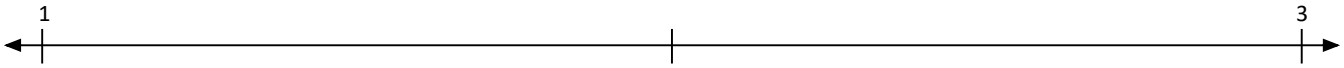

2 2.9 1.6 2.5

4.

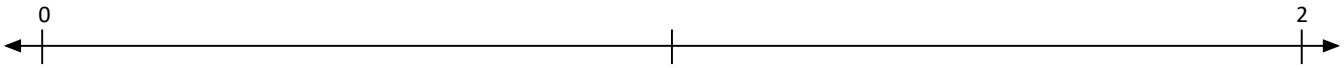

0.2 0.8 0.4 0.6

5.

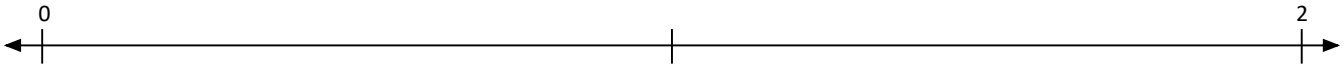

0.4 1.7 1.3 0.9

© https://worksheetplace.com Image: Scrappindoodles.ca

Score: /

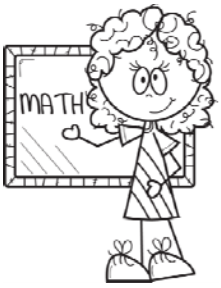

Name:

Plotting Decimals

Look carefully at the numberline and determine where each number should be placed:

Identify where each set of points should be placed on the number lines below.

1.

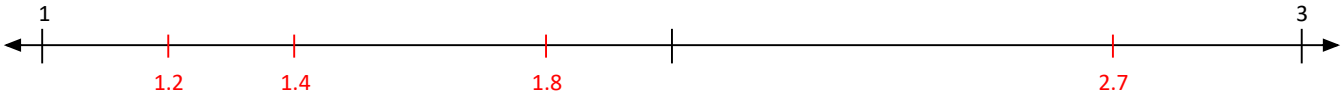

2.7 1.8 1.2 1.4

2.

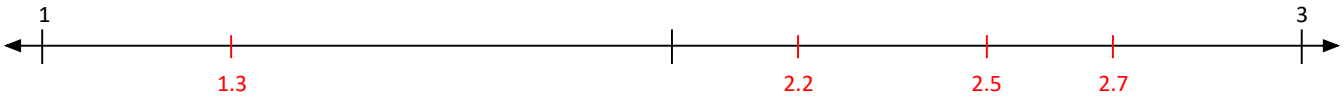

2.7 1.3 2.2 2.5

3.

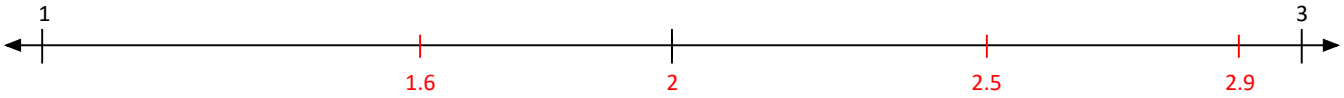

2 2.9 1.6 2.5

4.

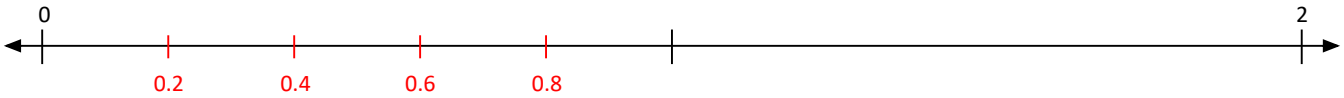

0.2 0.8 0.4 0.6

5.

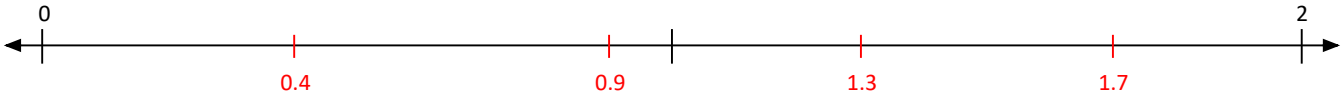

0.4 1.7 1.3 0.9

© https://worksheetplace.com Image: Scrappindoodles.ca

Score: /16