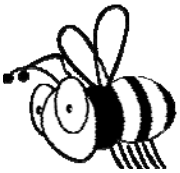

Name_____

Place Value

How many hundreds, tens and ones?

405		_____		_____	☐ _____
723		_____		_____	☐ _____
677		_____		_____	☐ _____
780		_____		_____	☐ _____
903		_____		_____	☐ _____
333		_____		_____	☐ _____
566		_____		_____	☐ _____

© *http://worksheetplace.com*