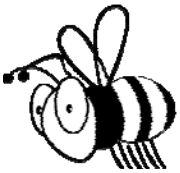

Name_____

Place Value

How many hundreds, tens and ones?

970		_____		_____	☐ _____
444		_____		_____	☐ _____
783		_____		_____	☐ _____
436		_____		_____	☐ _____
368		_____		_____	☐ _____
329		_____		_____	☐ _____
546		_____		_____	☐ _____

© *http://worksheetplace.com*