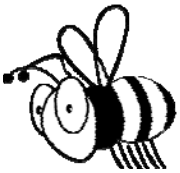

Name_____

Place Value

How many hundreds, tens and ones?

167		_____		_____	☐ _____
347		_____		_____	☐ _____
865		_____		_____	☐ _____
592		_____		_____	☐ _____
480		_____		_____	☐ _____
608		_____		_____	☐ _____
893		_____		_____	☐ _____

© http://worksheetplace.com