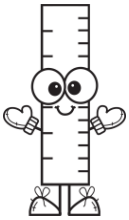

Name:

Perimeter Of Triangles

Find the perimeter of the triangles. Answer using the correct units.

1.

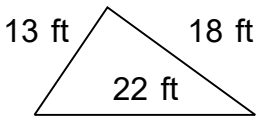

2.

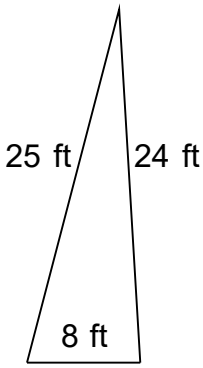

3.

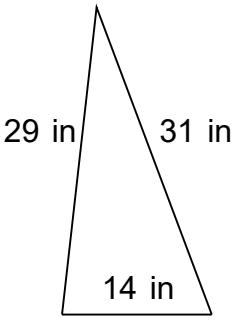

4.

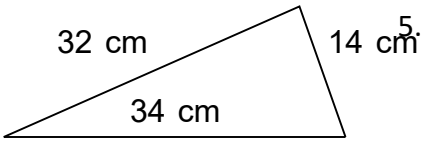

5.

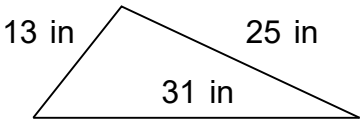

6.

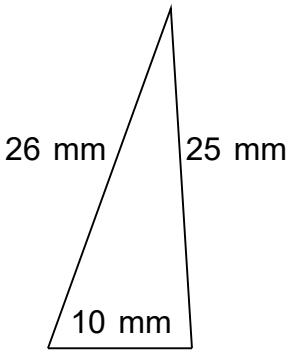

7.

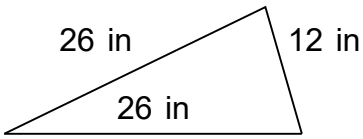

8.

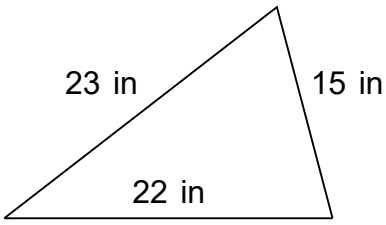

9.

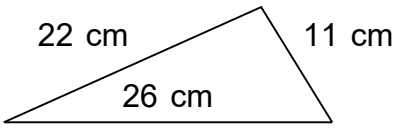

10.

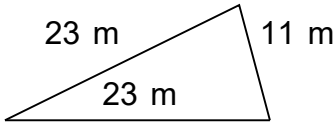

© https://worksheetplace.com

Score: /10

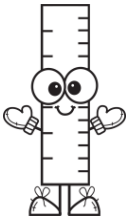

Name:

Perimeter Of Triangles

Find the perimeter of the triangles. Answer using the correct units.

1.

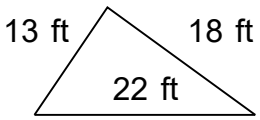

A = 117.04 ft²

2.

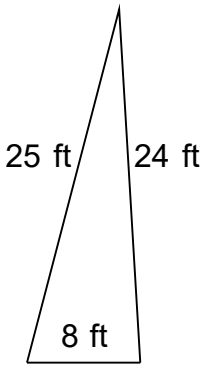

A = 95.68 ft²

3.

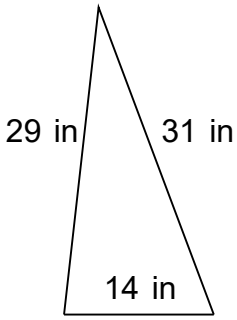

A = 201.6 in²

4.

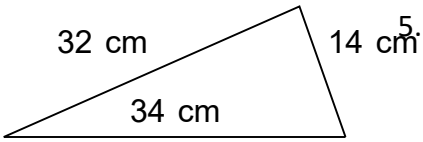

A = 219.64 cm²

5.

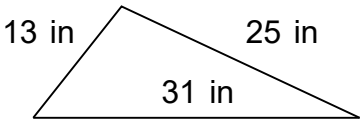

A = 161.82 in²

6.

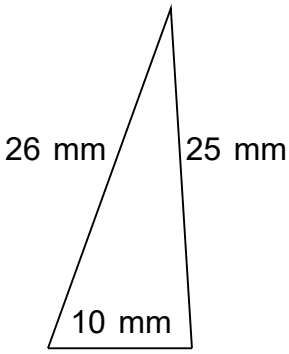

A = 123.9 mm²

7.

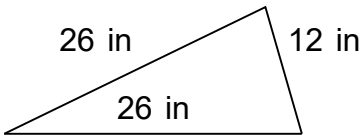

A = 145.86 in²

8.

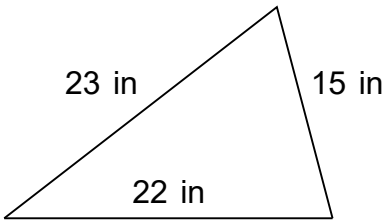

A = 157.3 in²

9.

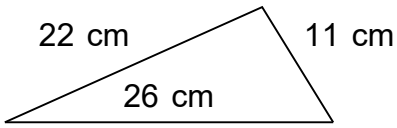

A = 117 cm²

10.

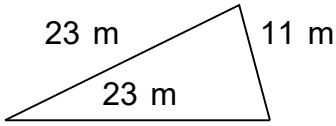

A = 117.3 m²