Name:

Perimeter of Squares and Rectangles

Find the perimeter of the squares and rectangles. Answer using the correct units.

1.

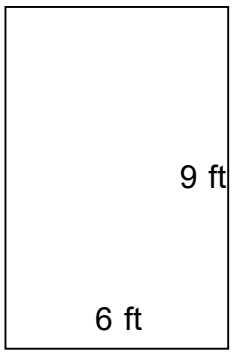

2.

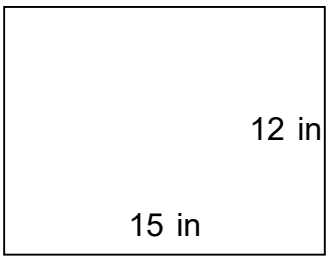

3.

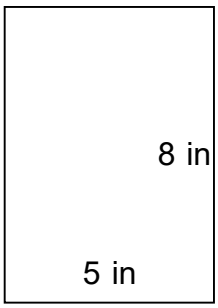

4.

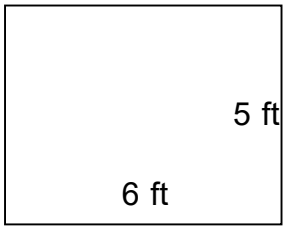

5.

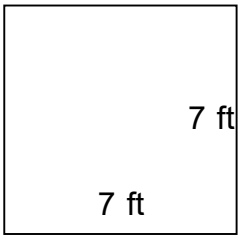

6.

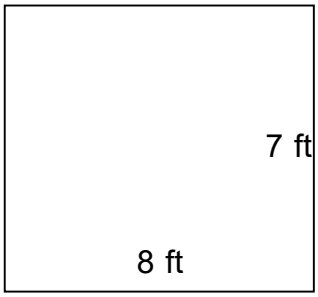

7.

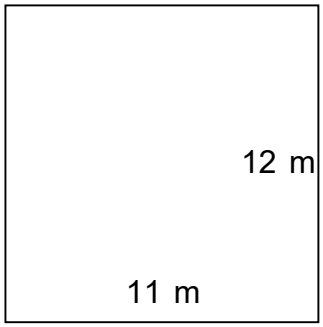

8.

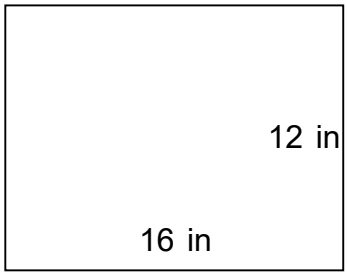

9.

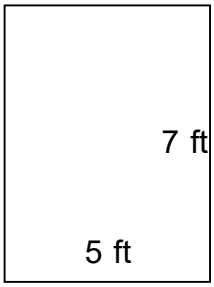

10.

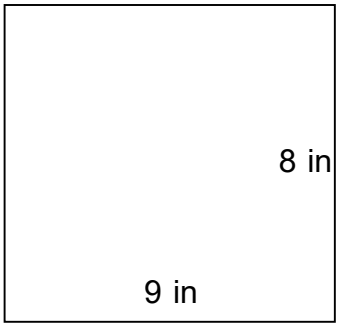

© https://worksheetplace.com

Score: /10

Name:

Perimeter of Squares and Rectangles

Find the perimeter of the squares and rectangles. Answer using the correct units.

1.

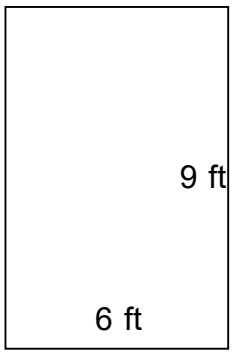

P = 30 ft

2.

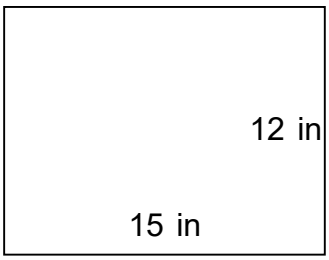

P = 54 in

3.

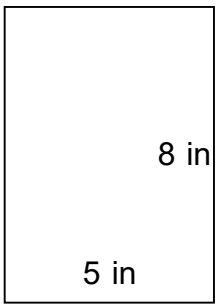

P = 26 in

4.

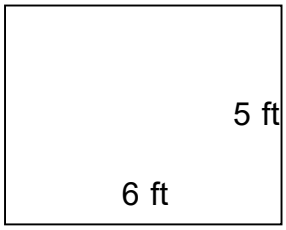

P = 22 ft

5.

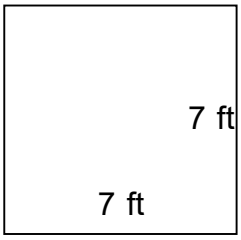

P = 28 ft

6.

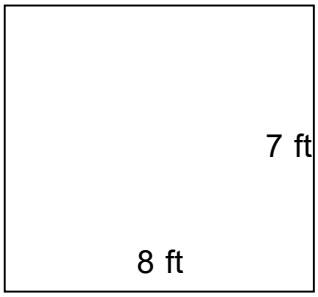

P = 30 ft

7.

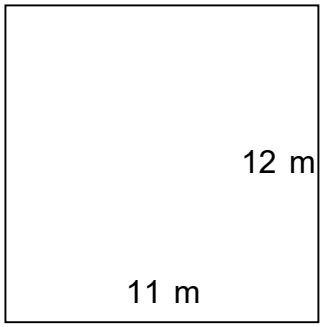

P = 46 m

8.

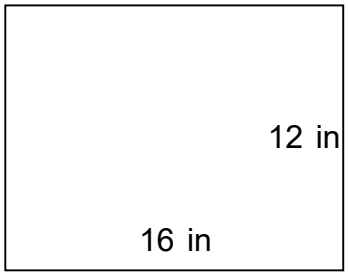

P = 56 in

9.

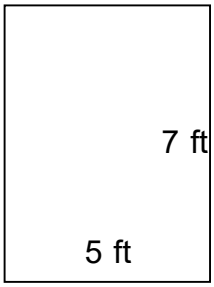

P = 24 ft

10.

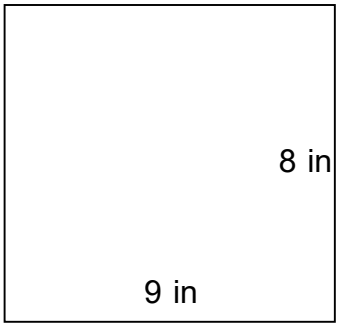

P = 34 in

© https://worksheetplace.com

Score: /10