What is Matter?
Solids, Liquids and Gas

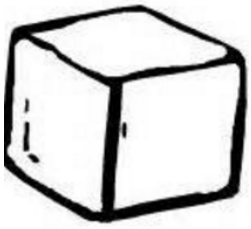
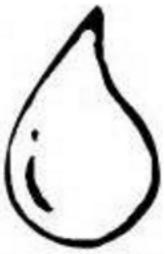
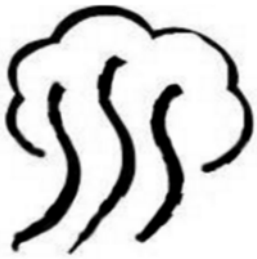

By_____

http://worksheetplace.com

A _____ is a solid.

A_____ is a liquid

http://worksheetplace.com

A _____ A_____

is a liquid. is a solid

http://worksheetplace.com

A _____ A_____

is a solid. is a liquid.

http://worksheetplace.com

A _____ A_____

is a gas. is a solid.

http://worksheetplace.com

A _____ A_____

is solid. is a liquid.

©http://worksheetplace.com