Name:

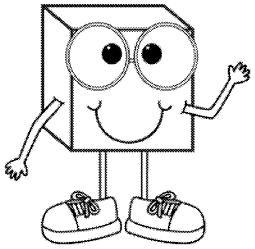

Identify the Fraction in the 100 Blocks

Identify the Fraction:

1. 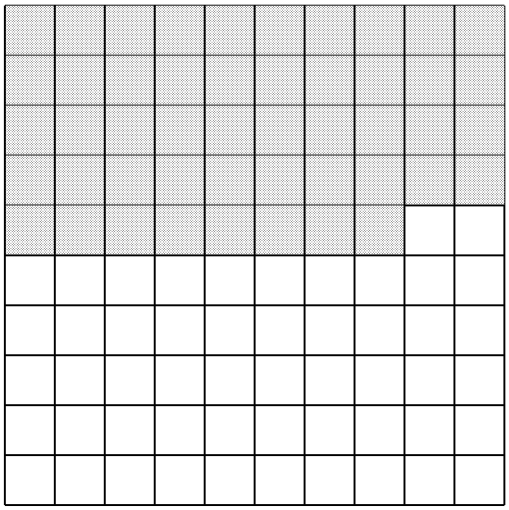 =

2. 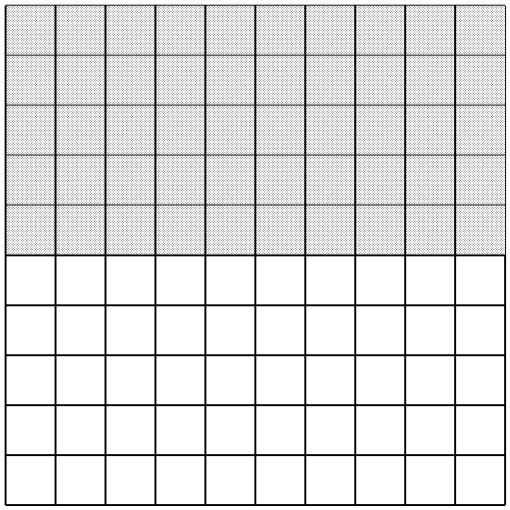 =

3. 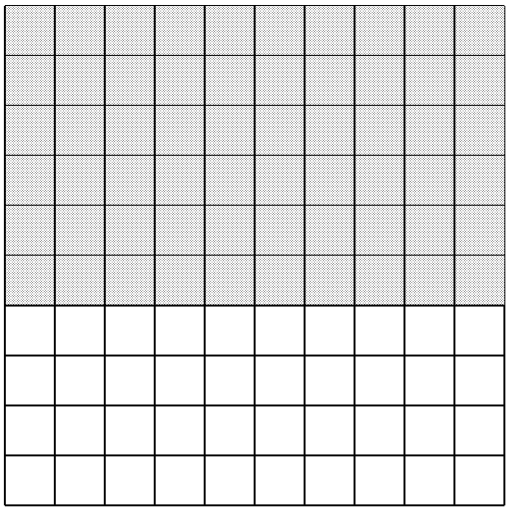 =

4. 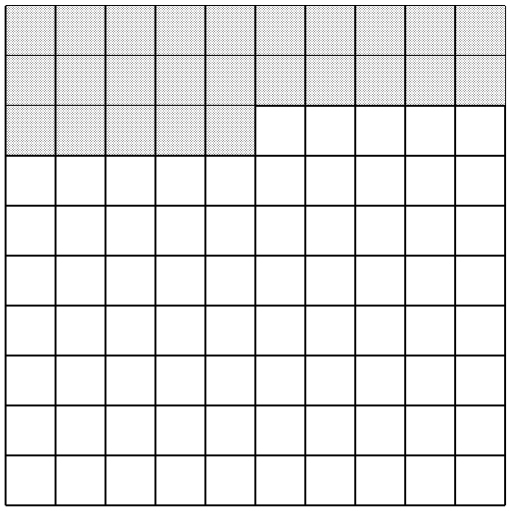 =

© https://worksheetplace.com Image: Scrappindoodles.ca

Score: /4

Name:

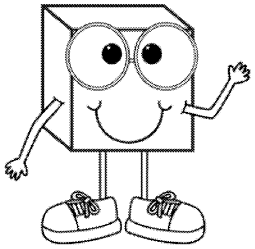

Identify the Fraction in the 100 Blocks

Identify the Fraction:

1. 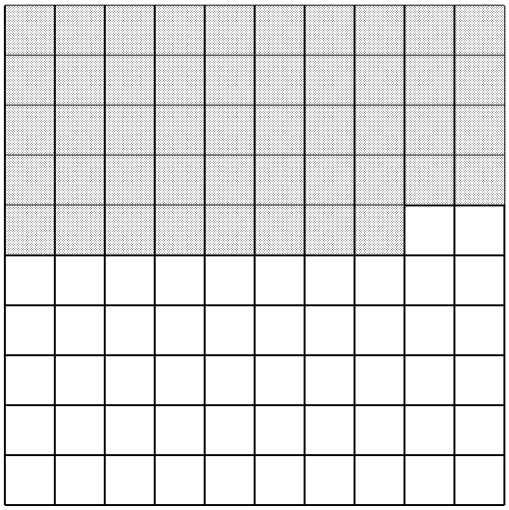 $= \frac{12}{25}$

2. 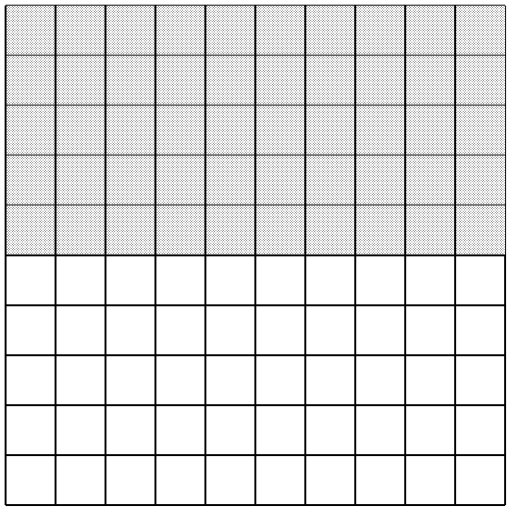 $= \frac{1}{2}$

3. 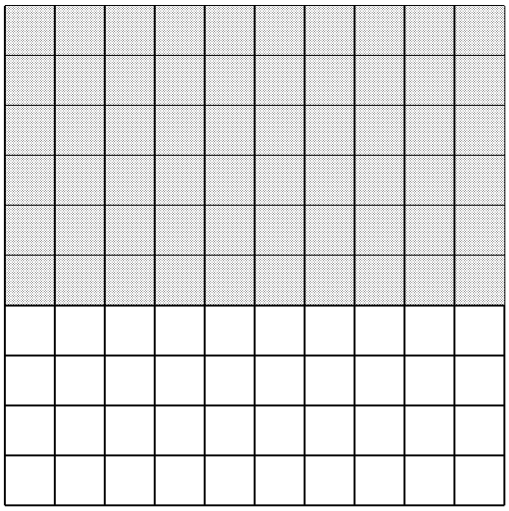 $= \frac{3}{5}$

4. 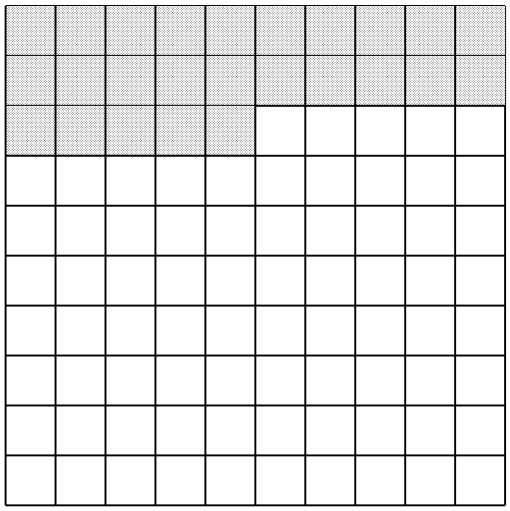 $= \frac{1}{4}$

© https://worksheetplace.com Image: Scrappindoodles.ca

Score: /4