Name:

Fact Families

9 × 7 = 63 | 63 ÷ 7 = 9
7 × 7 = 63 | 63 ÷ 9 = 7

9
7 63

Complete the Multiplication/Division fact families using only the 3 numbers given:

9
3 27

___ × ___ = ___ | ___ ÷ ___ = ___
___ × ___ = ___ | ___ ÷ ___ = ___

12
3 4

___ × ___ = ___ | ___ ÷ ___ = ___
___ × ___ = ___ | ___ ÷ ___ = ___

22
2 11

___ × ___ = ___ | ___ ÷ ___ = ___
___ × ___ = ___ | ___ ÷ ___ = ___

45
5 9

___ × ___ = ___ | ___ ÷ ___ = ___
___ × ___ = ___ | ___ ÷ ___ = ___

32
4 8

___ × ___ = ___ | ___ ÷ ___ = ___
___ × ___ = ___ | ___ ÷ ___ = ___

©http://worksheetplace.com