Name:

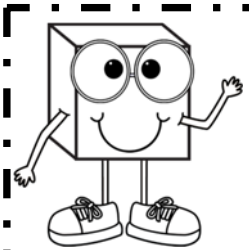

How Many are Needed?

Circle or **color** how many 10 strips and 1 cubes are needed to make the number?

1.

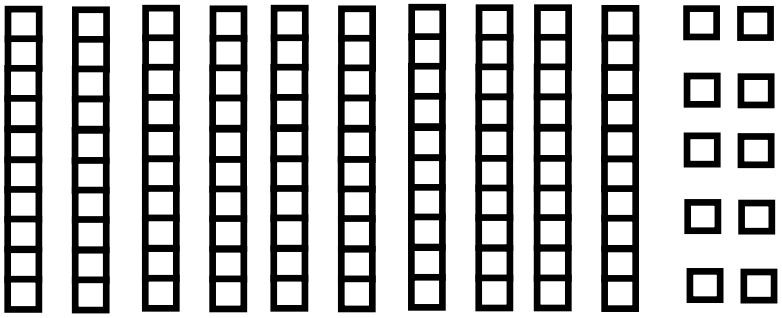

15

2.

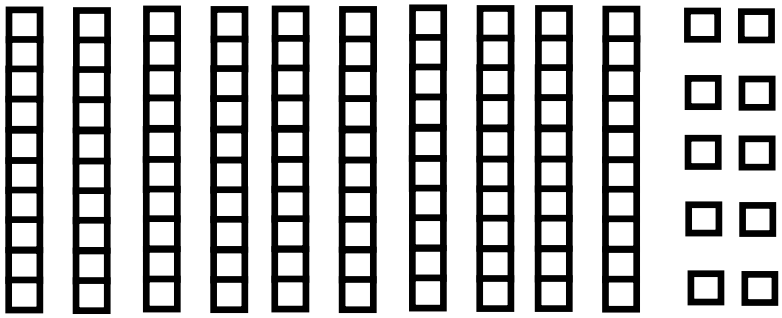

27

3.

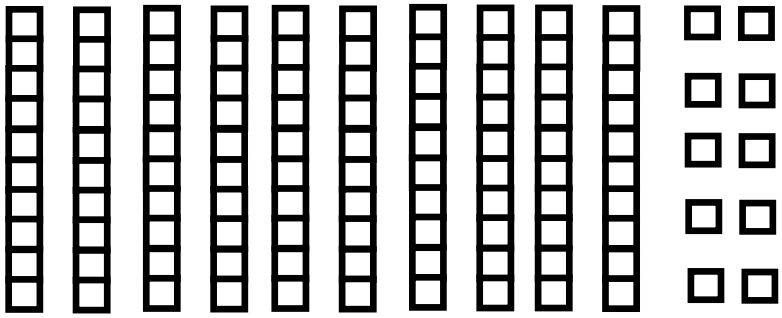

49

4.

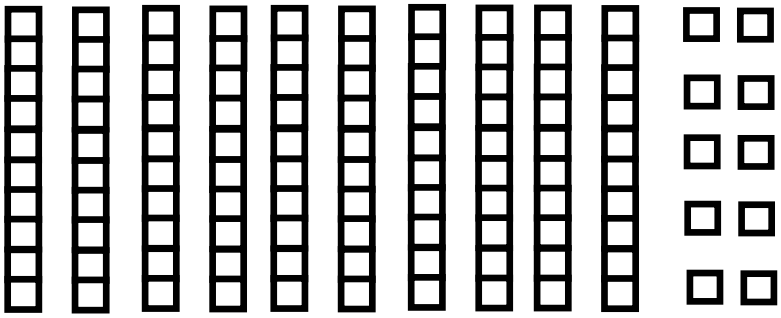

37

© https://worksheetplace.com Image: https://scrappindoodles.ca