Name:

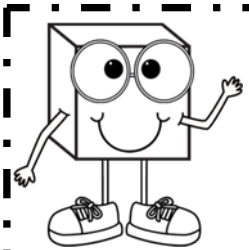

How Many are Needed?

Circle or **color** how many 10 strips and 1 cubes are needed to make the number?

1. 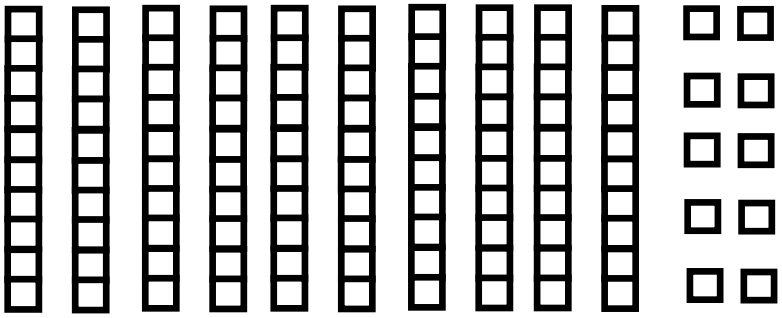 39

2. 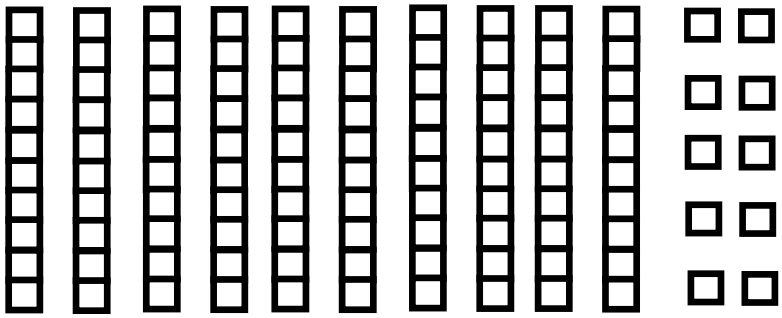 28

3. 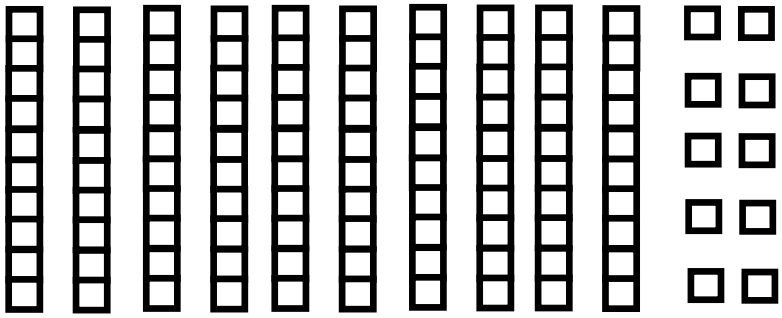 14

4. 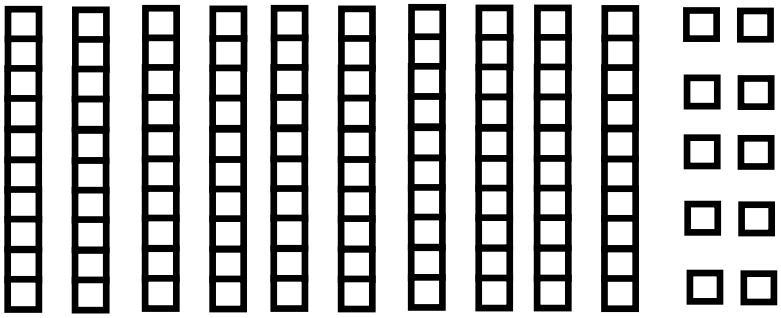 47

© https://worksheetplace.com Image: https://scrappindoodles.ca