Name:

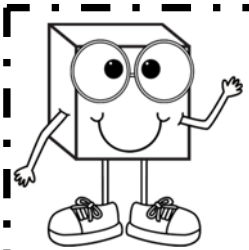

How Many are Needed?

Circle or **color** how many 10 strips and 1 cubes are needed to make the number?

1. 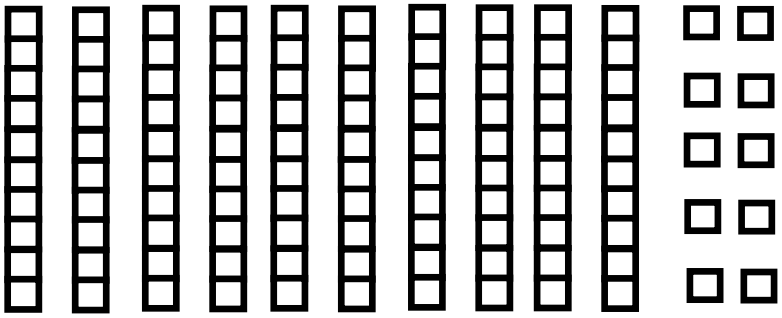

59

2. 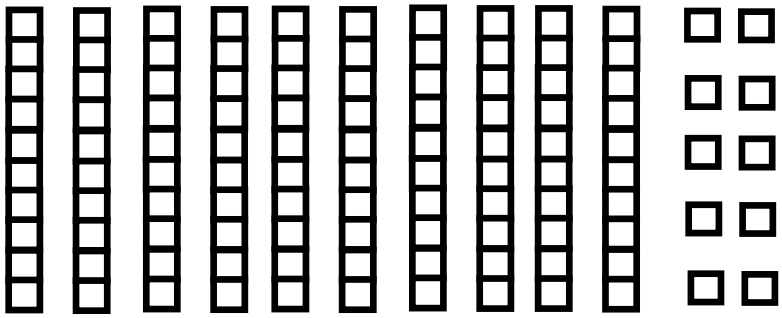

62

3. 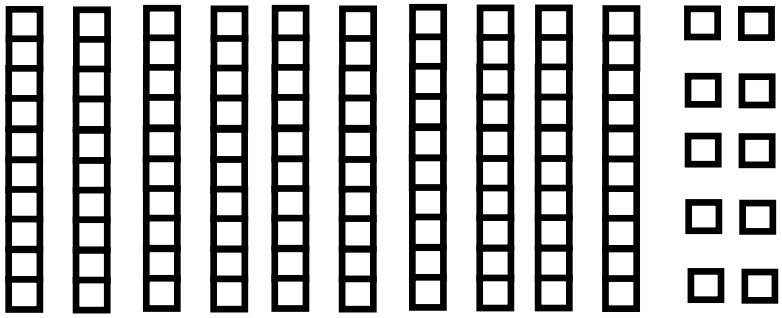

96

4. 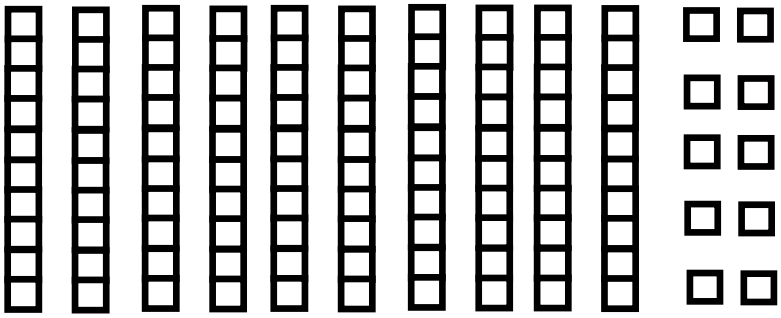

57

© https://worksheetplace.com Image: https://scrappindoodles.ca