Name:

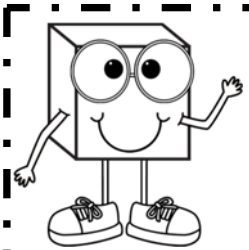

How Many are Needed?

Circle or **color** how many 10 strips and 1 cubes are needed to make the number?

1.

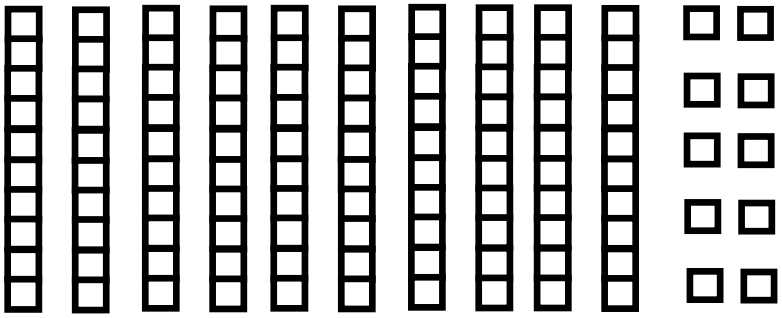

45

2.

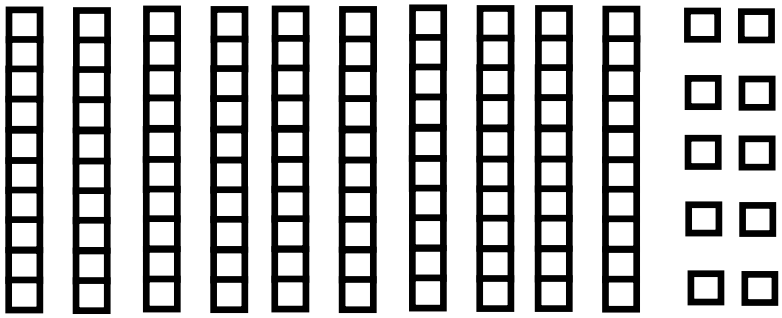

37

3.

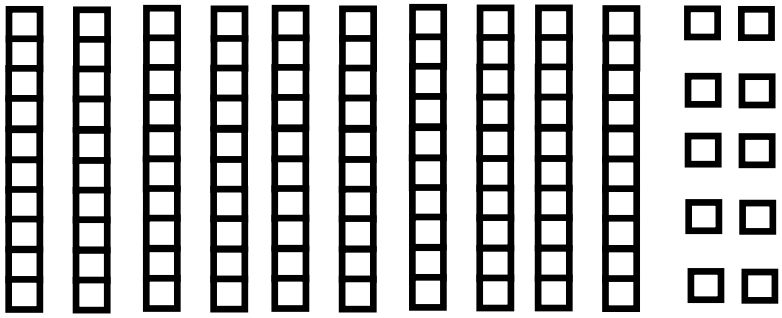

44

4.

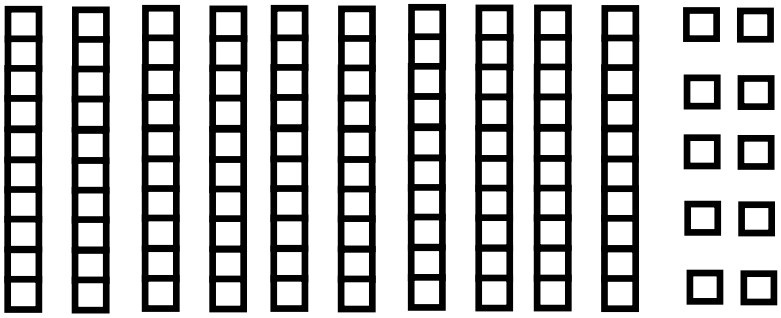

26

© https://worksheetplace.com Image: https://scrappindoodles.ca