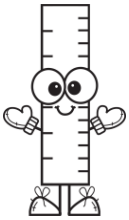

Name:

Ilqg#wkh#Duhd#ri#Wudsh}rlgv#dqg Sdudoohorjudpv

What is the area of each of the trapezoids and parrallelograms? Answer using the correct units.

1.

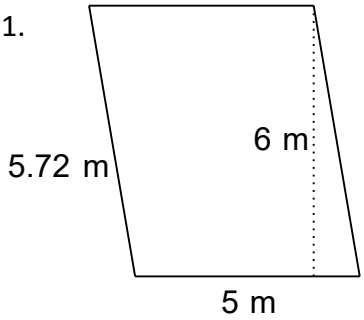

2.

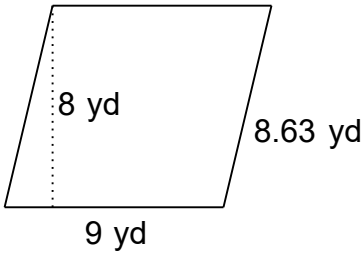

3.

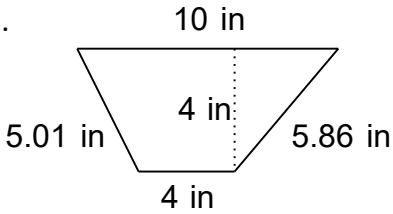

4.

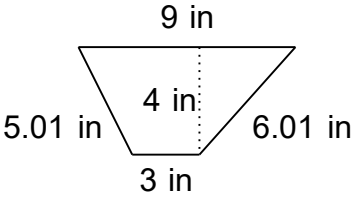

5.

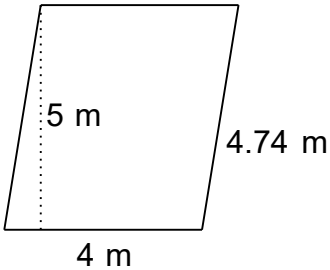

6.

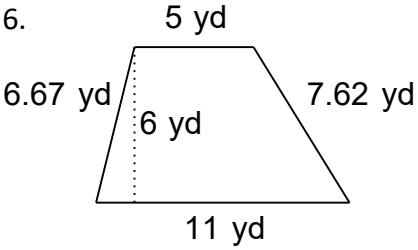

7.

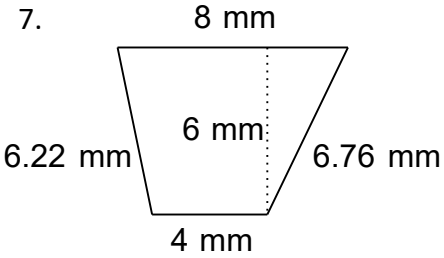

8.

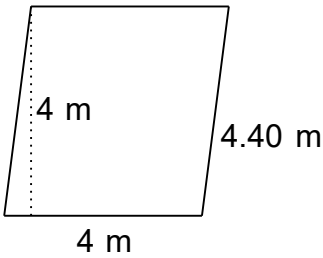

9.

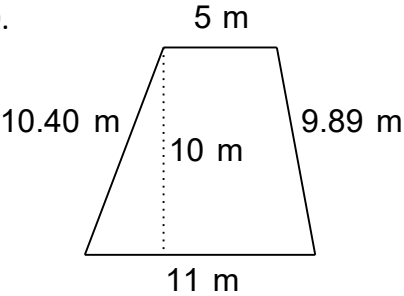

10.

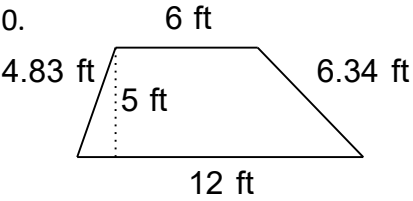