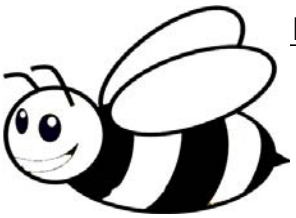

Name: _____

Time Passages: To the Minute Worksheet 1

Draw the clock hands to show the passage of time.

1.

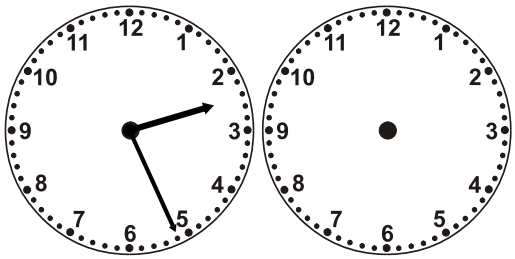

What time will it be in 4 hours 49 minutes?

2.

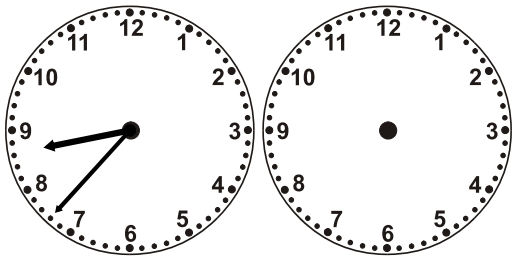

What time will it be in 7 hours 33 minutes?

3.

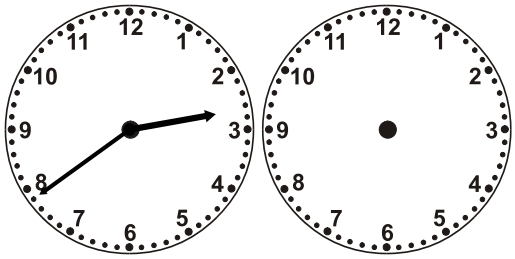

What time will it be in 6 hours 11 minutes?

4.

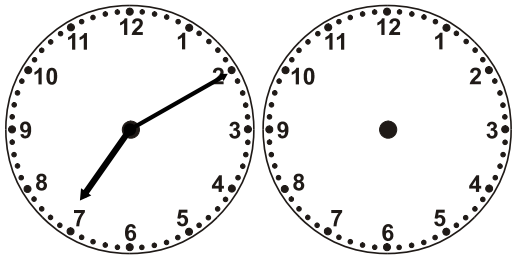

What time will it be in 6 hours 38 minutes?

5.

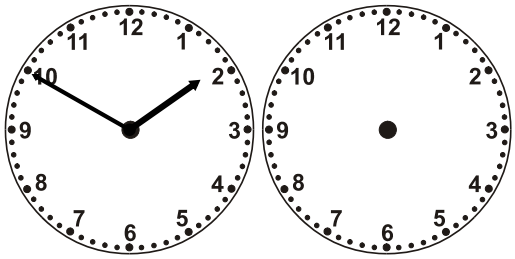

What time will it be in 2 hours 49 minutes?

6.

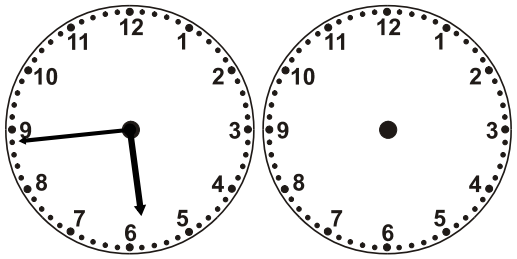

What time will it be in 6 hours 48 minutes?

7.

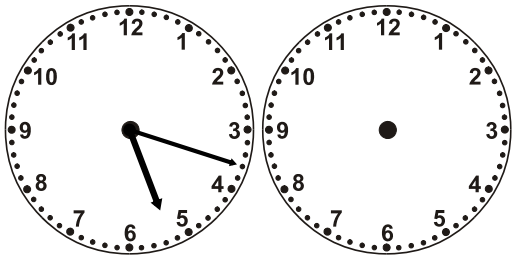

What time will it be in 3 hours 22 minutes?

8.

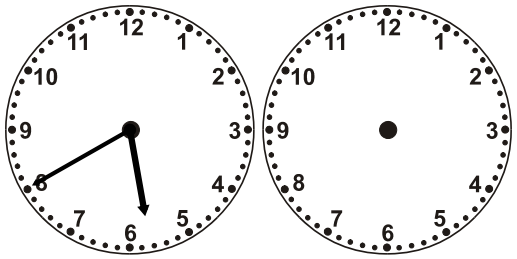

What time will it be in 3 hours 43 minutes?

Name: _____

Time Passages: To the Minute Worksheet 1

Draw the clock hands to show the passage of time.

1.

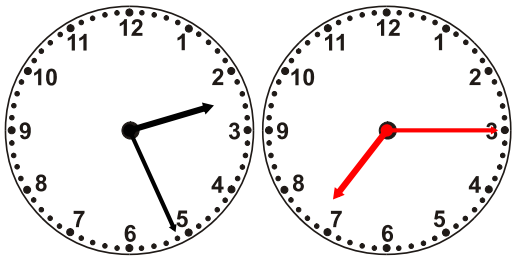

What time will it be in 4 hours 49 minutes?

2.

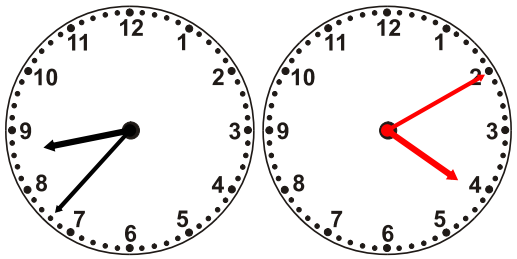

What time will it be in 7 hours 33 minutes?

3.

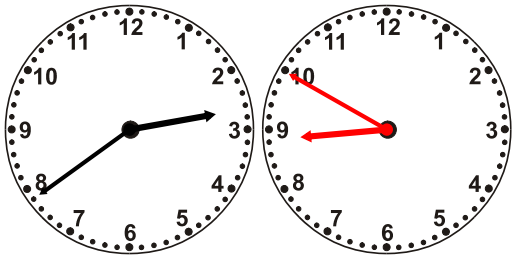

What time will it be in 6 hours 11 minutes?

4.

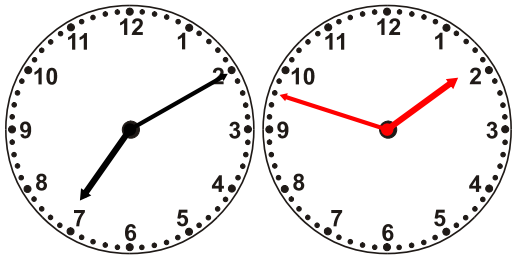

What time will it be in 6 hours 38 minutes?

5.

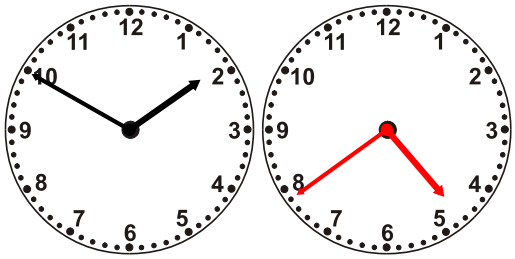

What time will it be in 2 hours 49 minutes?

6.

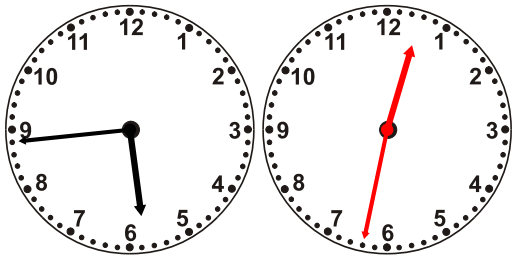

What time will it be in 6 hours 48 minutes?

7.

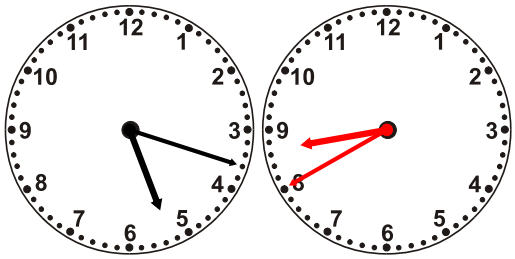

What time will it be in 3 hours 22 minutes?

8.

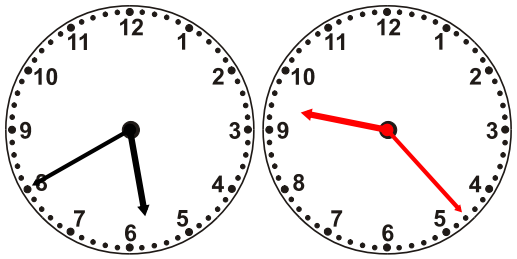

What time will it be in 3 hours 43 minutes?